سلسلة الجوهرة

جوهرة الرياضيات

الثاني

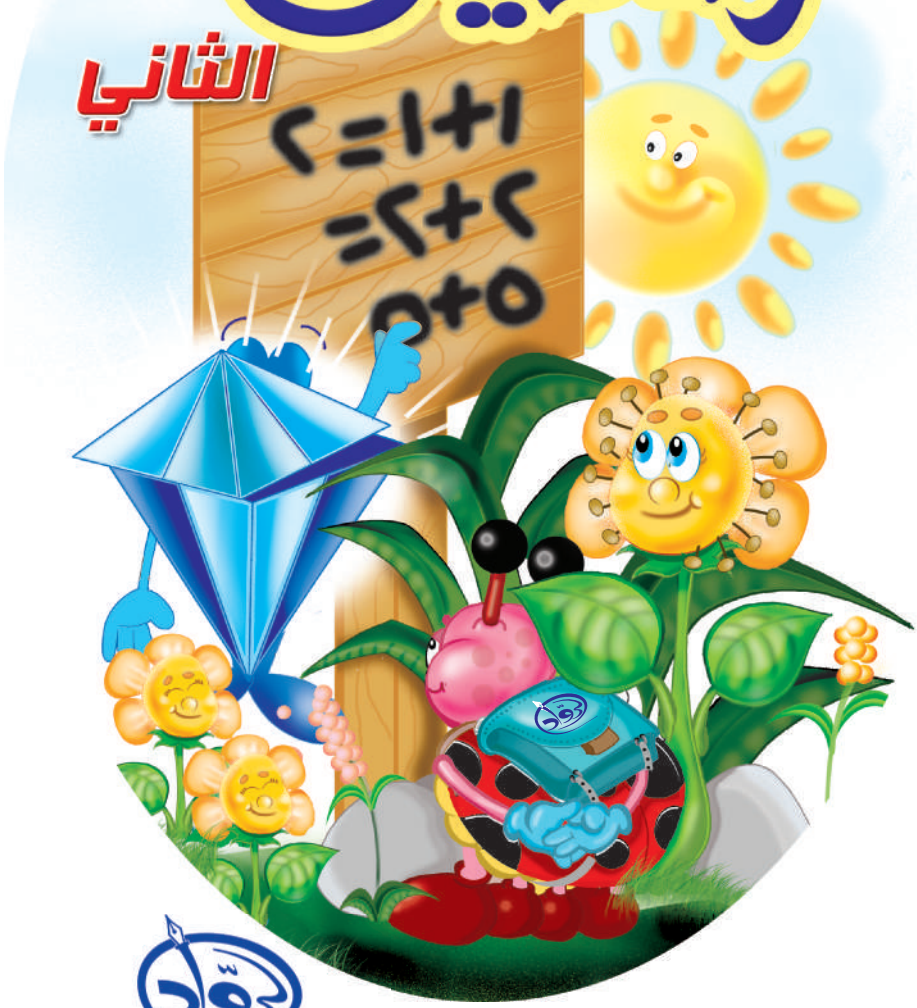

الرواد
www.alrowadpub.com

أصل

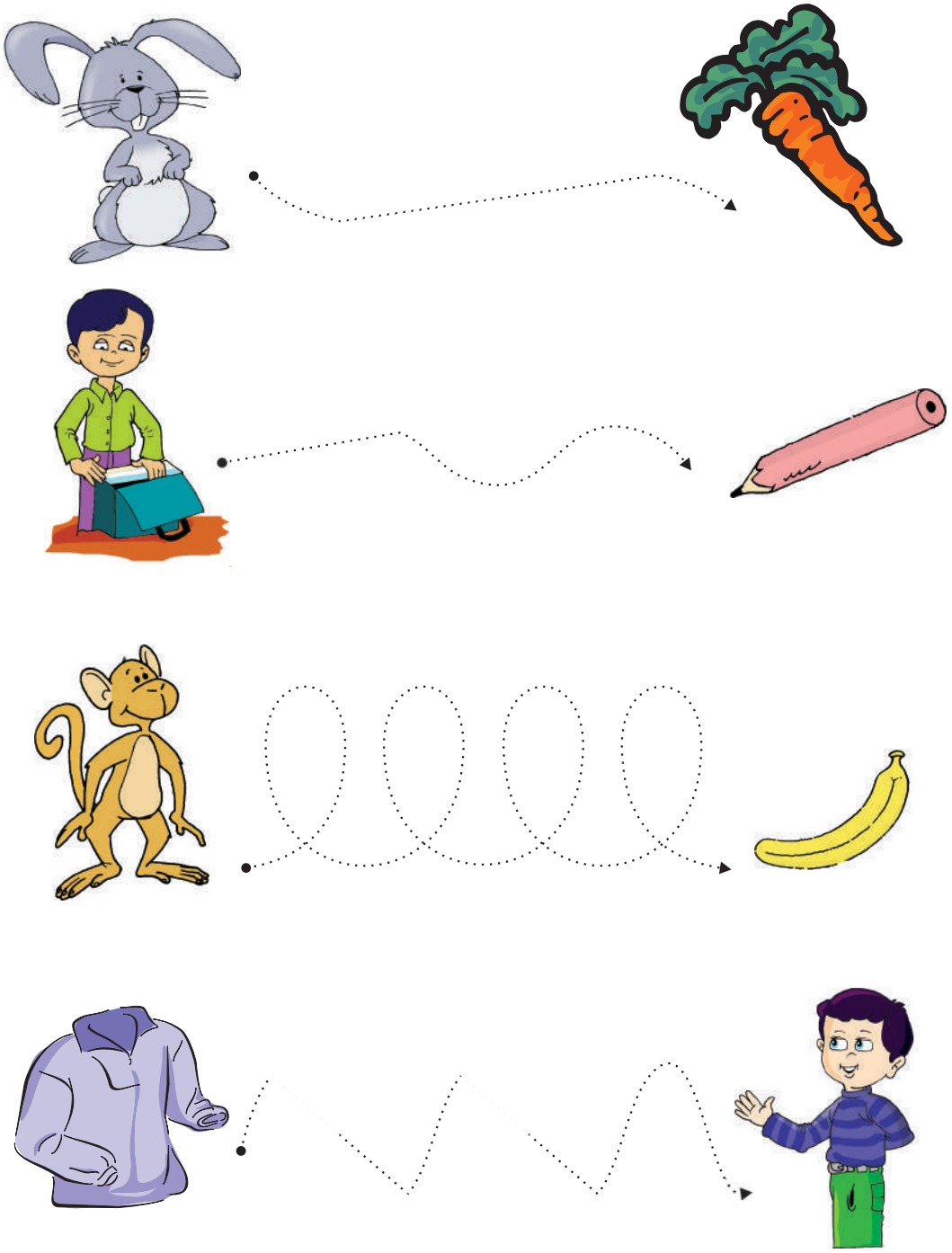

الألوان

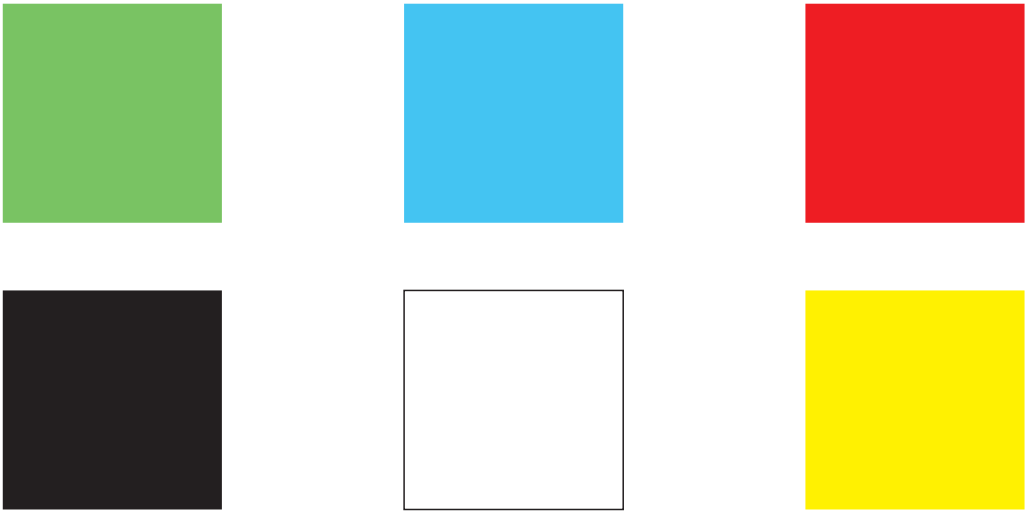

أصل

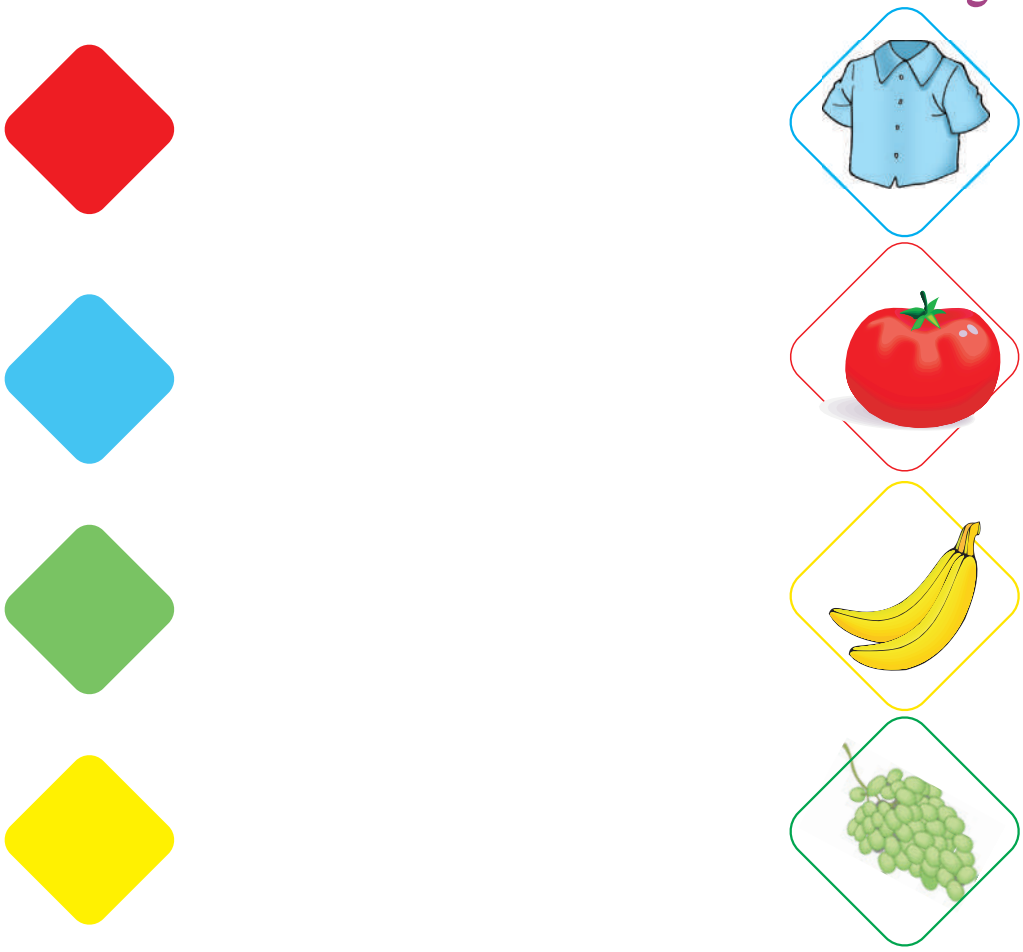

الأشكال

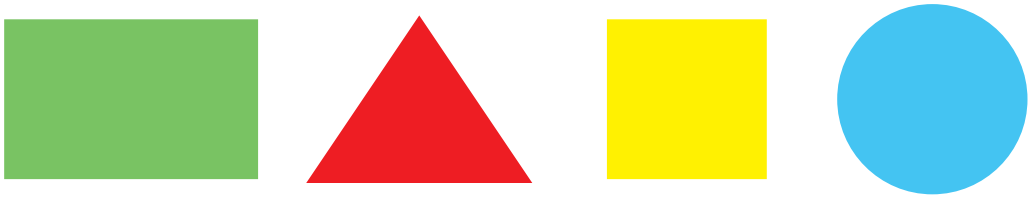

ألوّن

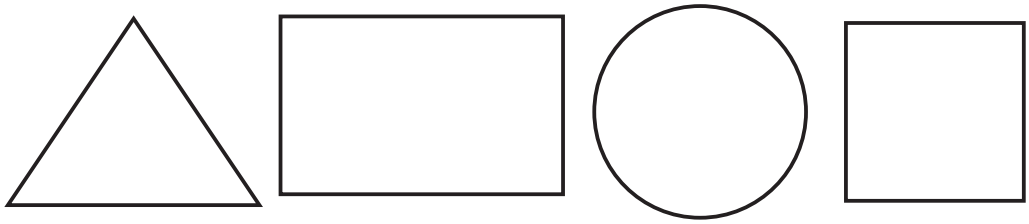

ألوّن

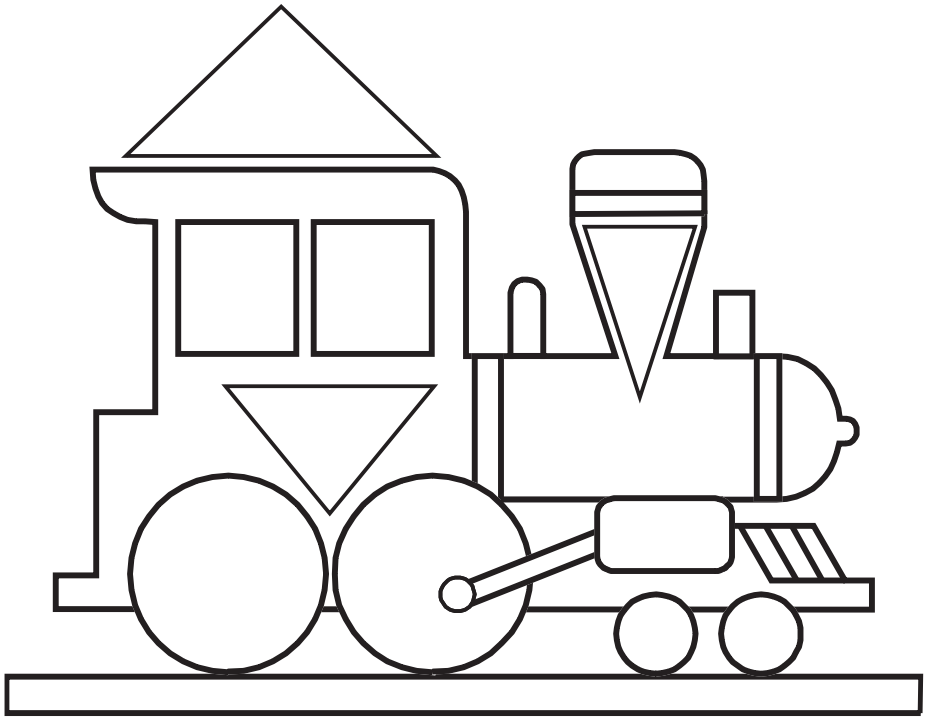

أضع ◯ حول الشكل المشابه

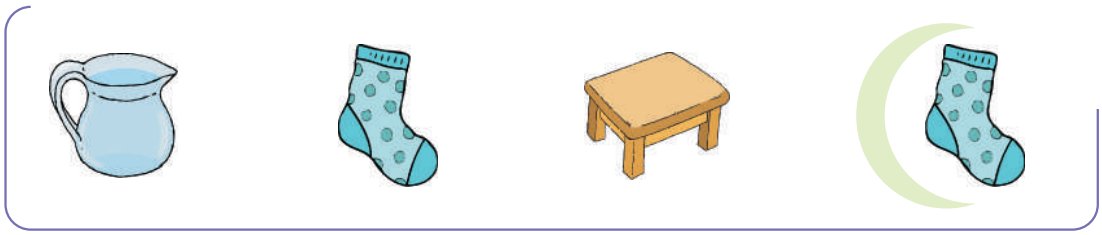

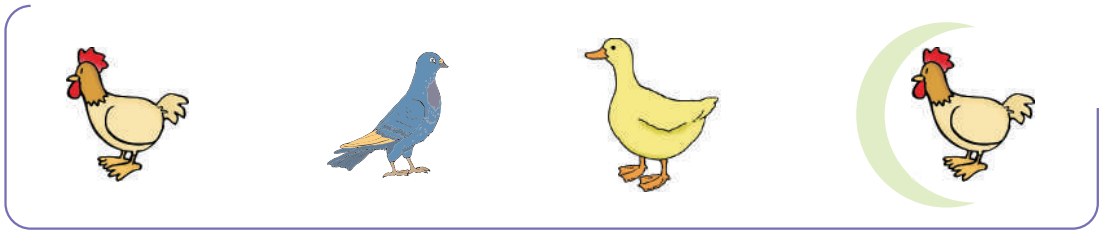

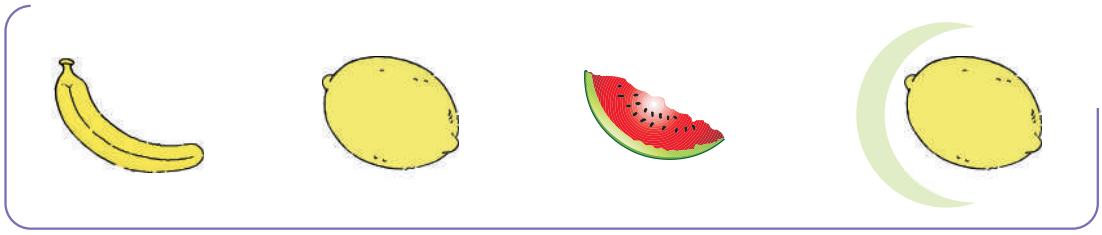

أضع ◯ حول الشكل المختلف

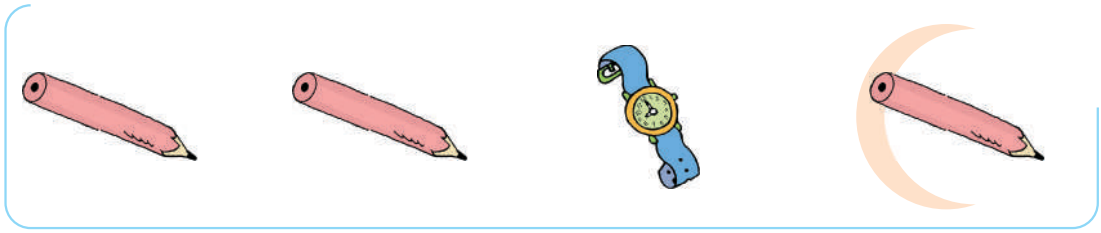

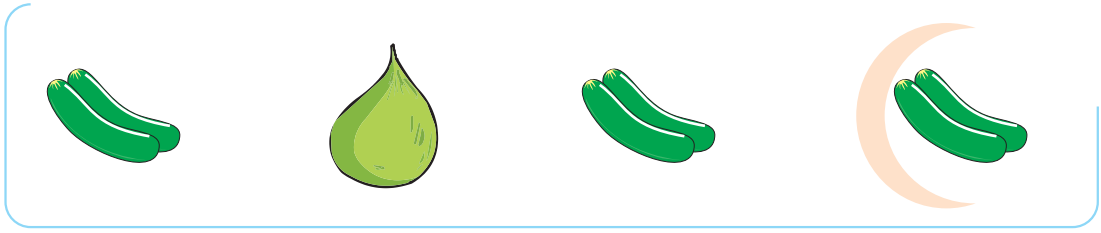

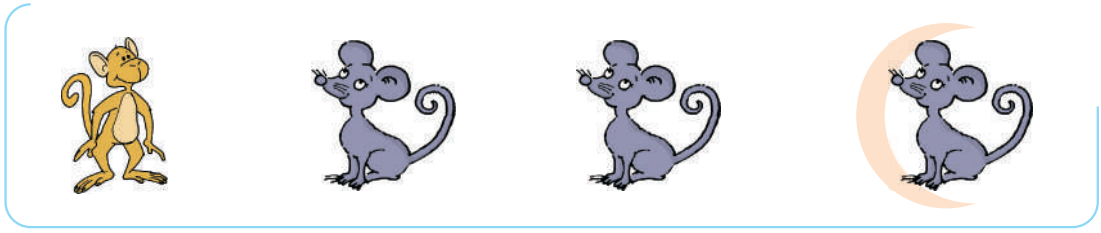

أتعلم

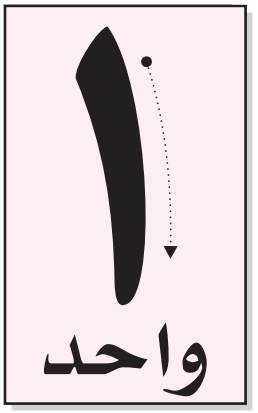

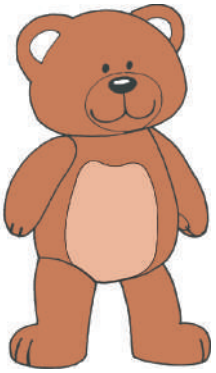

أكتب

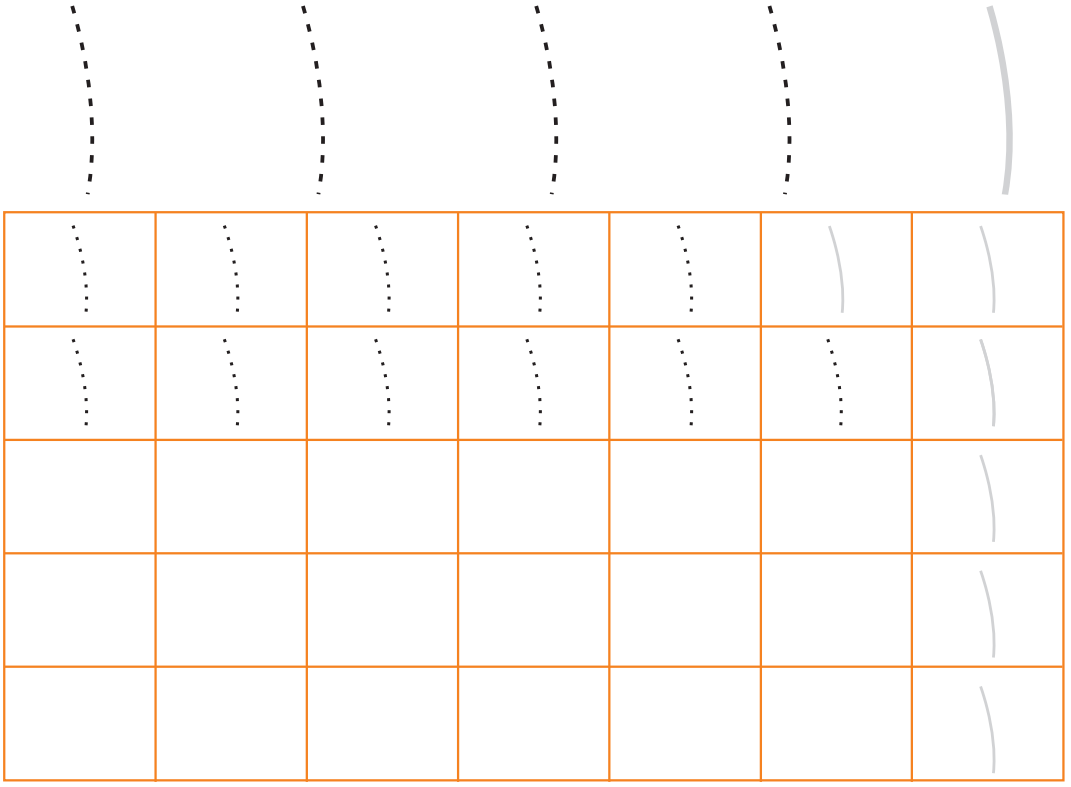

ألوّن

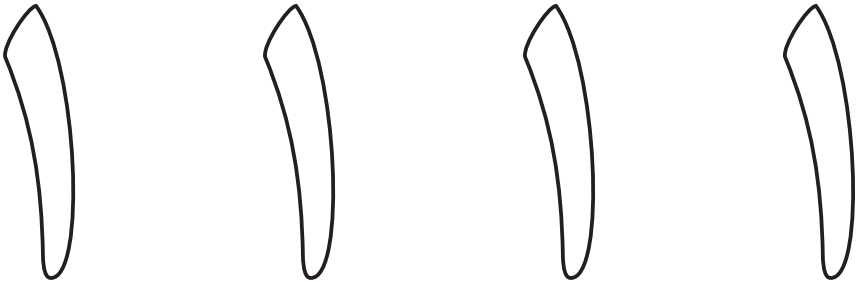

أتعلم

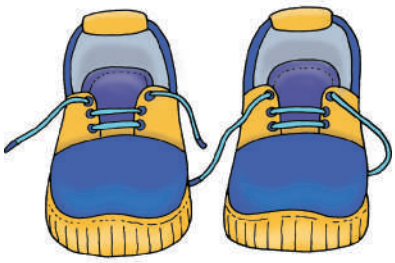

٢

اثنان

أكتب

٢ ٢ ٢ ٢ ٢

٢	٢	٢	٢	٢	٢	٢
٢	٢	٢	٢	٢	٢	٢
٢						
٢						
٢						

ألوّن

٢ ٢ ٢ ٢

أتعلم

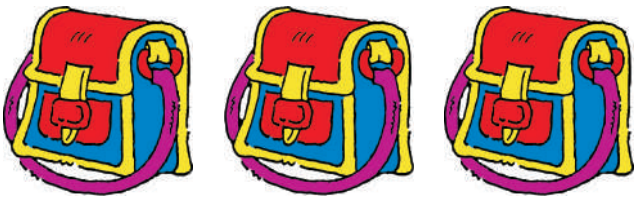

٣

ثلاثة

أكتب

٣ ٣ ٣ ٣

٣	٣	٣	٣	٣	٣	٣
٣	٣	٣	٣	٣	٣	٣
						٣
						٣
						٣

ألوّن

٣ ٣ ٣ ٣

أكتب العدد المناسب أسفل الصورة

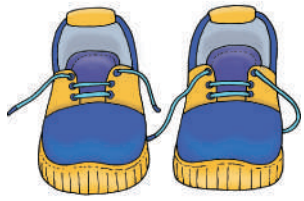

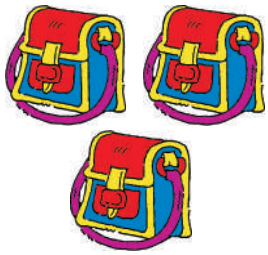

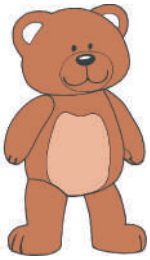

أكتب

١				
٢				
٣				

أضع ◯ حول الرقم الصحيح

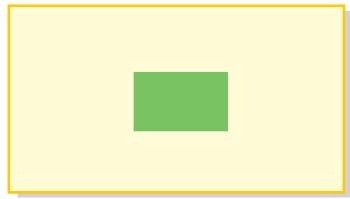

١ ٢ ٣

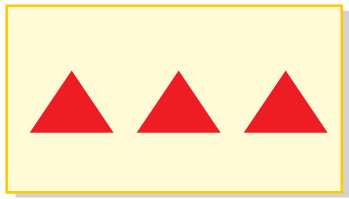

١ ٢ ٣

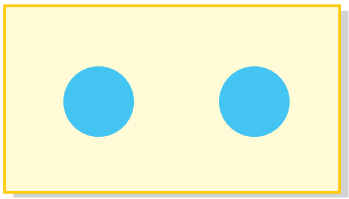

١ ٢ ٣

أوصل

١

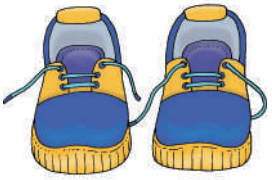

٢

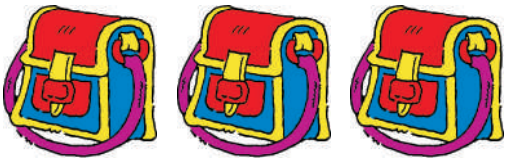

٣

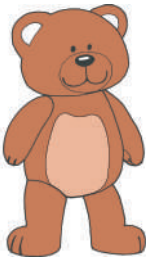

أكمل

١		

	٢	

ألوّن

١ ٢ ٣