سلسلة الجوهرة

جوهرة الرياضيات

الأول

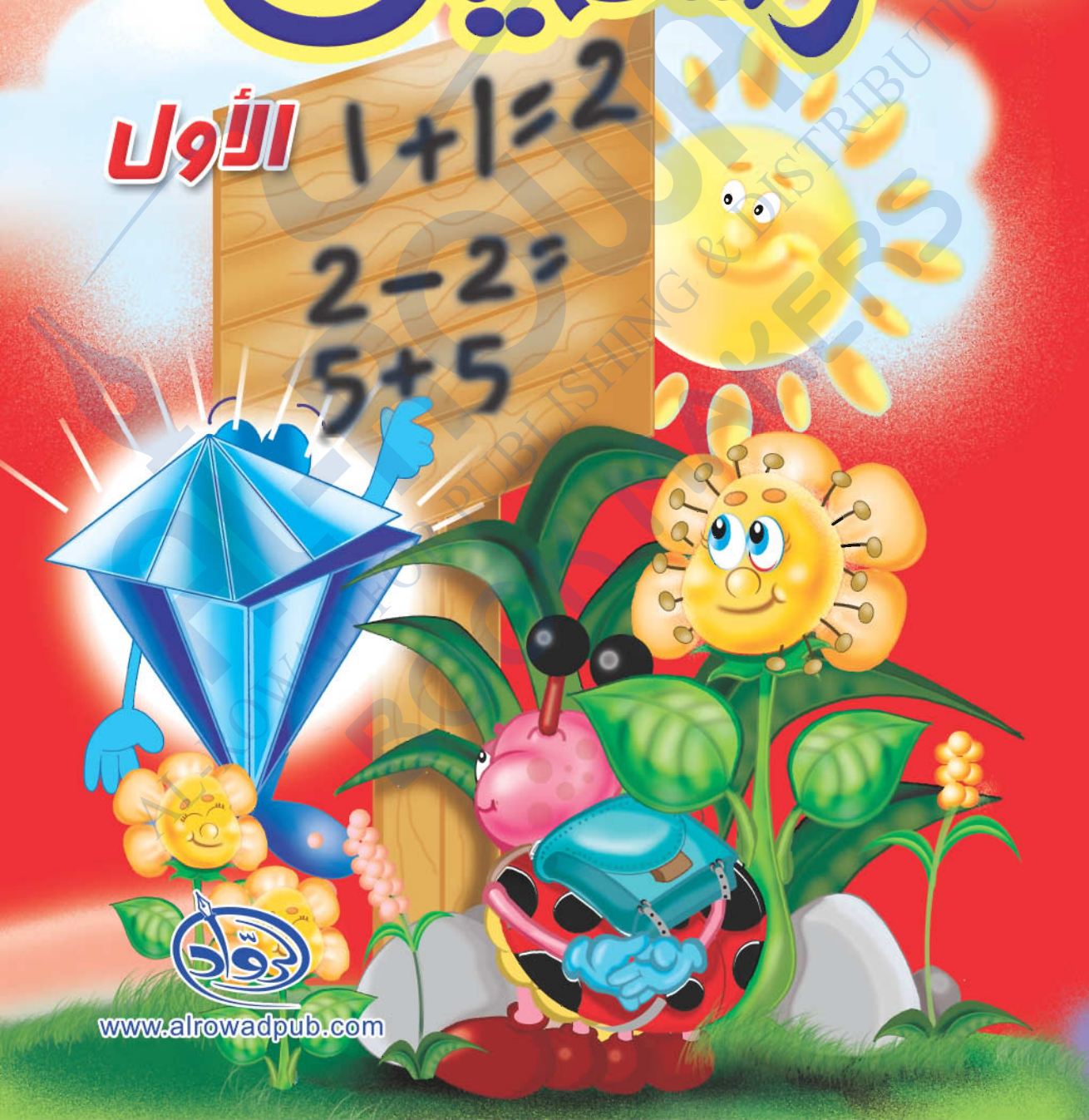

الرواد
www.alrowadpub.com

THE ROCKET PUBLISHERS
ALROWAD PUBLISHING & DISTRIBUTION

الألوان

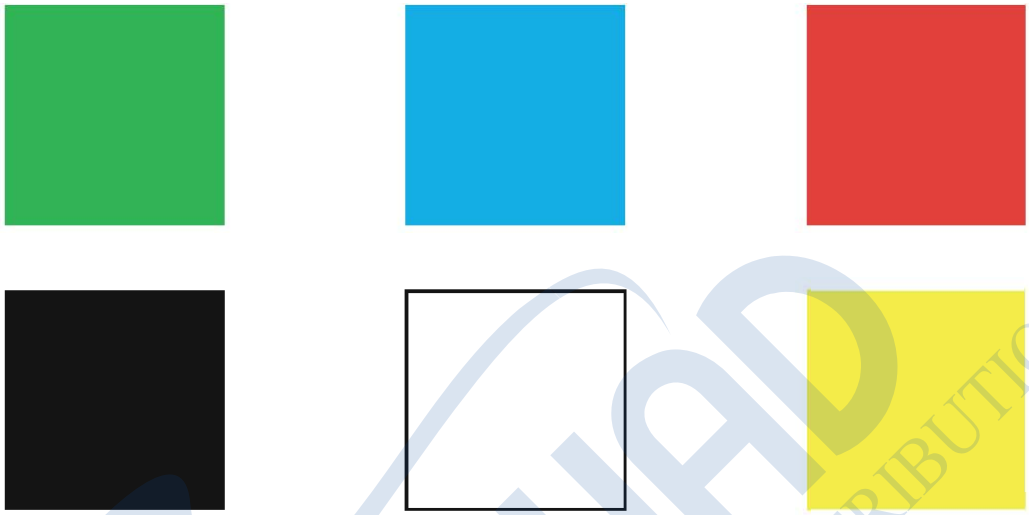

أصل

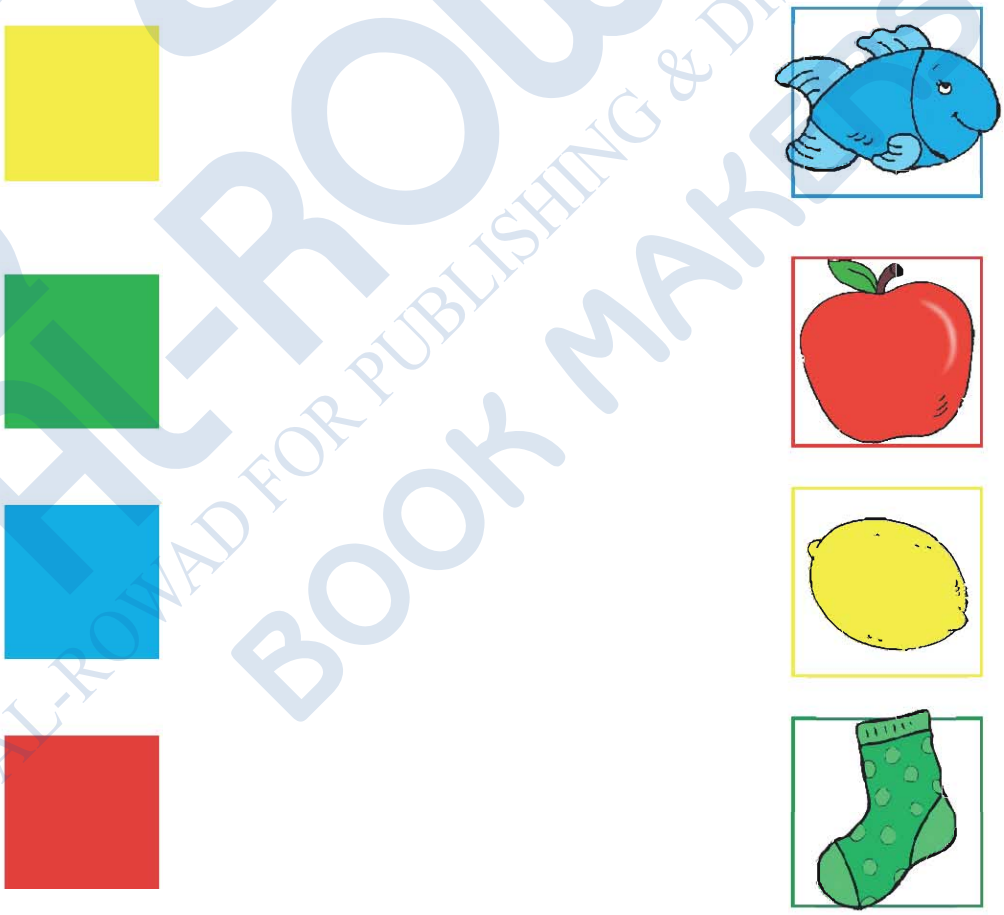

AL-ROWAD
AL-ROWAD FOR PUBLISHING & DISTRIBUTION
BOOK MAKERS

الأشكال

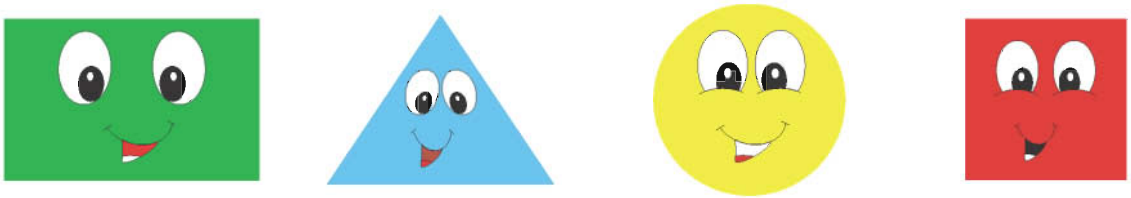

ألوّن

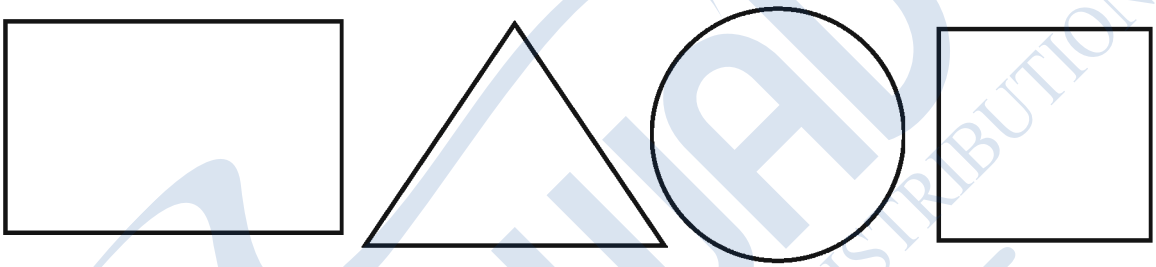

ألوّن

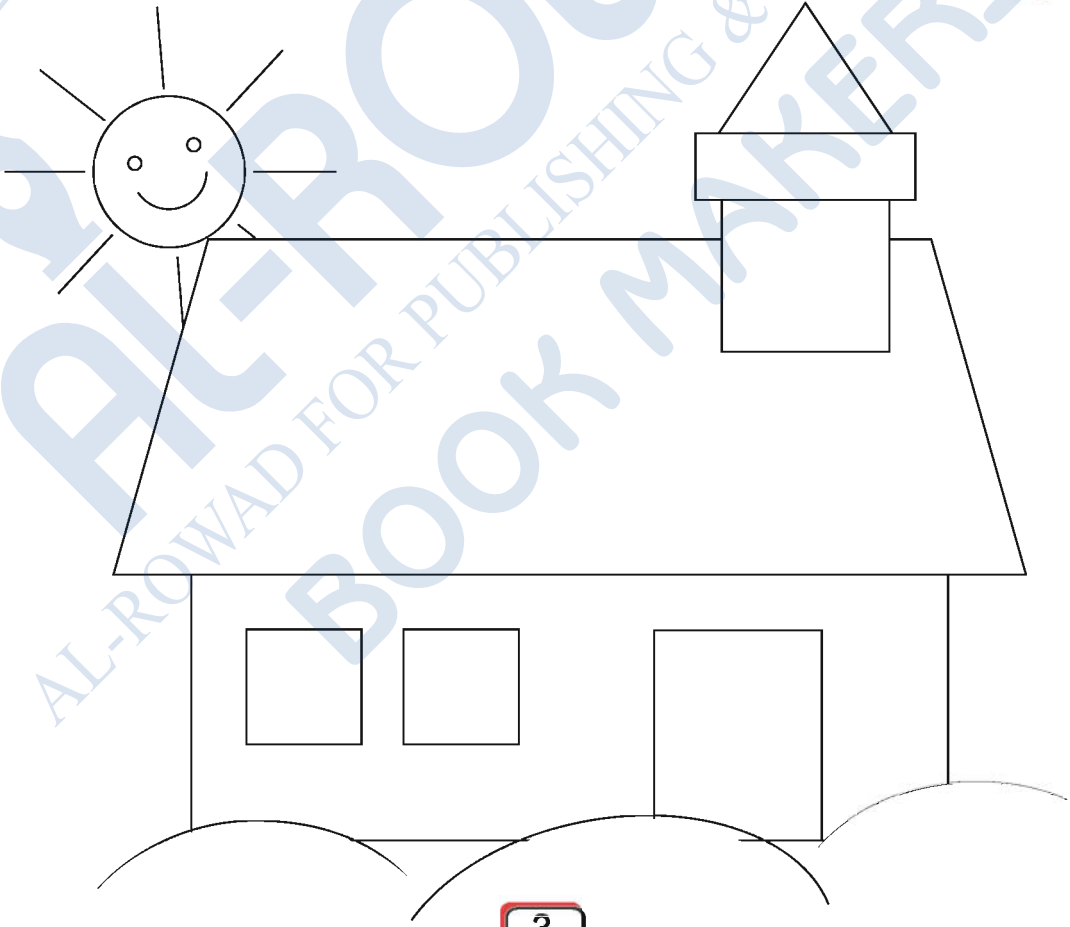

AL-ROWAD
AL-ROWAD FOR PUBLISHING & DISTRIBUTION
BOOK MAKERS

أضع ○ حول الشكل المشابه

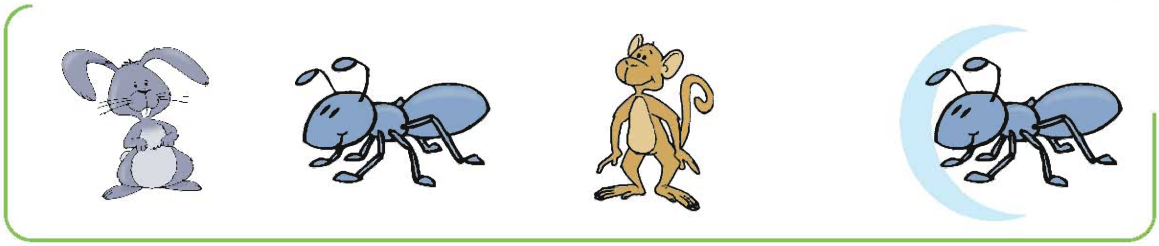

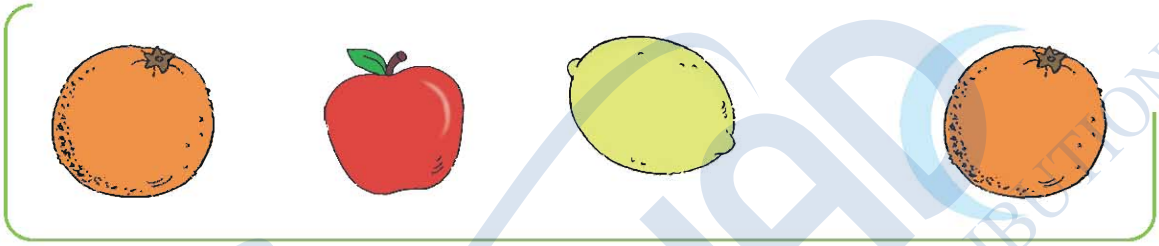

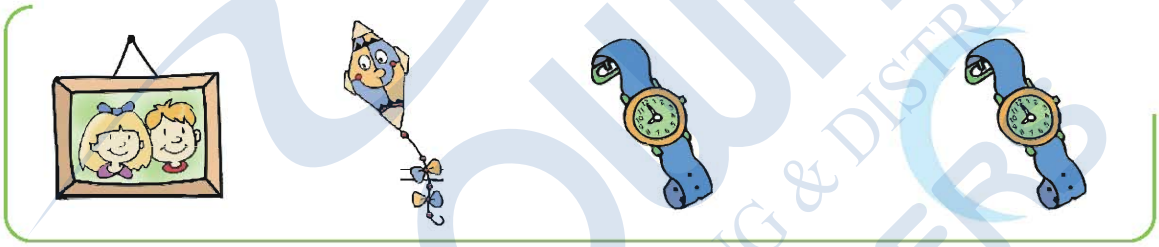

أضع ○ حول الشكل المختلف

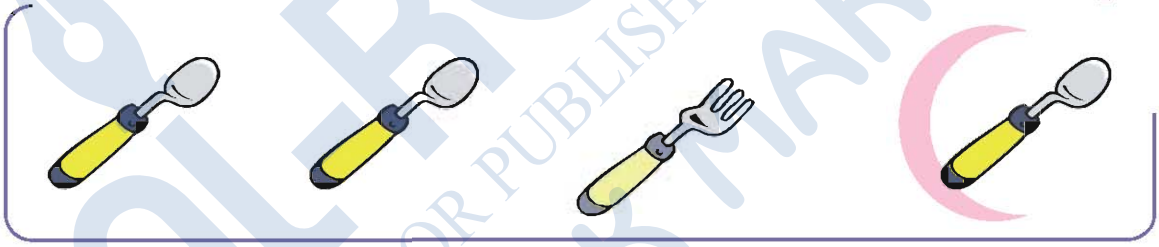

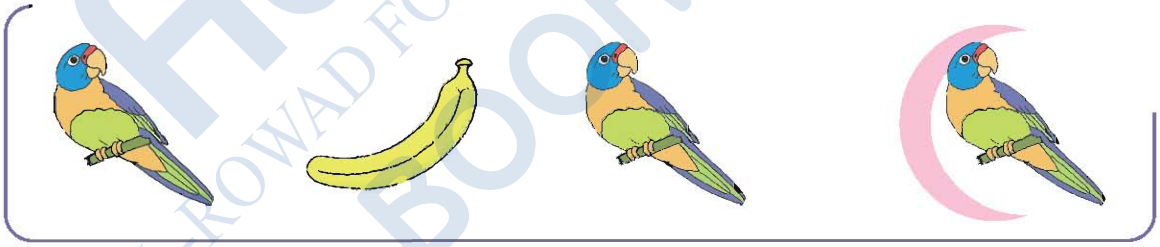

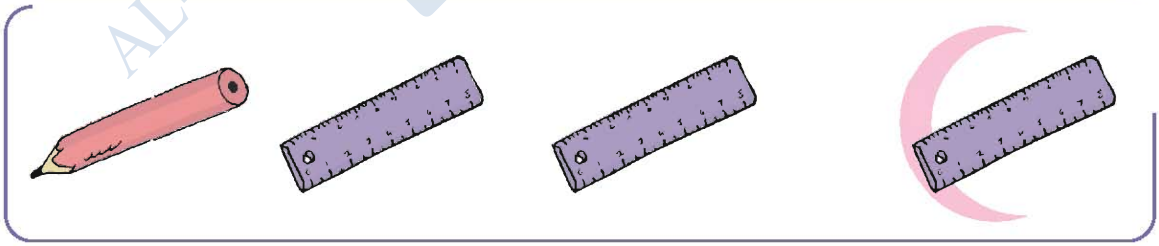

AL-ROWAD BOOK MARKERS
AL-ROWAD FOR PUBLISHING & DISTRIBUTION

أتعلم

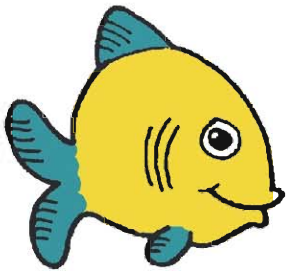

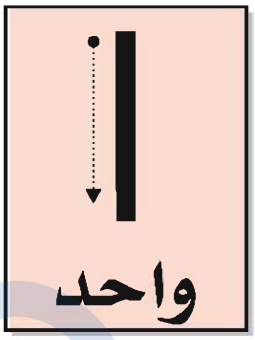

أكتب

ألوّن

AL-ROWAD
AL-ROWAD FOR PUBLISHING & DISTRIBUTION
BOOK MAKERS

أتعلم

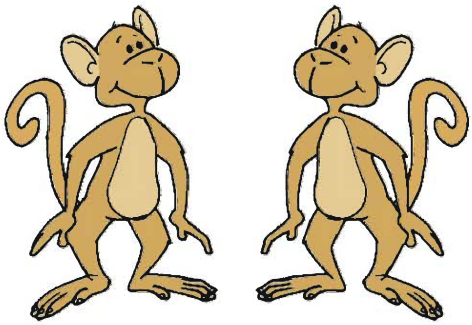

2

اثنان

أكتب

2 2 2 2 2

2	2	2	2	2	2	2
2	2	2	2	2	2	2

ألوّن

2 2 2 2

AL-ROWAD BOOK MAKERS
AL-ROWAD FOR PUBLISHING & DISTRIBUTION

أتعلم

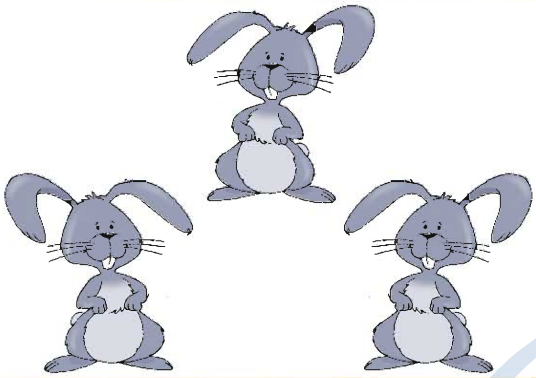

3

ثلاثة

أكتب

3 3 3 3 3

3	3	3	3	3	3	3
3	3	3	3	3	3	3

ألوّن

3 3 3 3

AL-ROWAD BOOK MAKERS
AL ROWAD FOR PUBLISHING & DISTRIBUTION

أكتب العدد المناسب أسفل الصورة

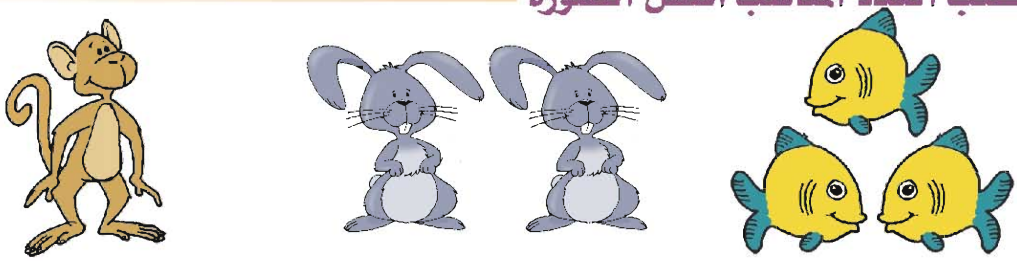

أكتب

1				
2				
3				

أضع ◯ حول الرقم الصحيح

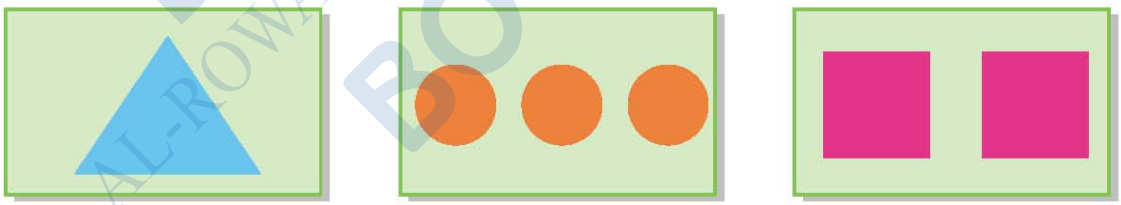

3 2 1 3 2 1 3 2 1

AL-ROWAD BOOK MAKERS
AL-ROWAD FOR PUBLISHING & DISTRIBUTION

أوصل

1	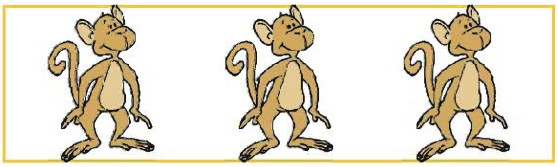
2	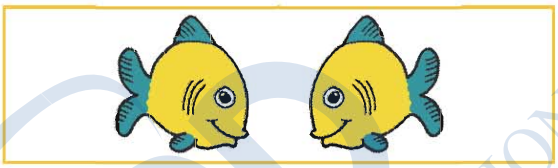
3	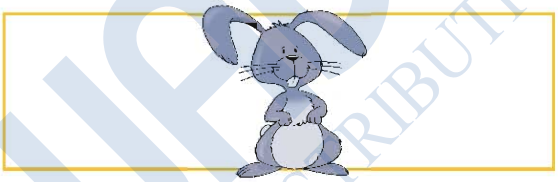

أكمل

	2		1		3

ألوّن

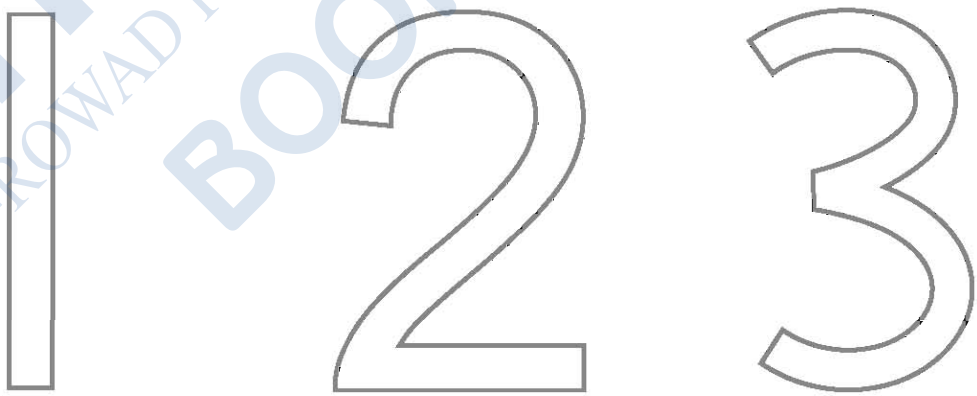

AL-ROWAD BOOK MAKERS
AL-ROWAD FOR PUBLISHING & DISTRIBUTION

الطويل والقصير

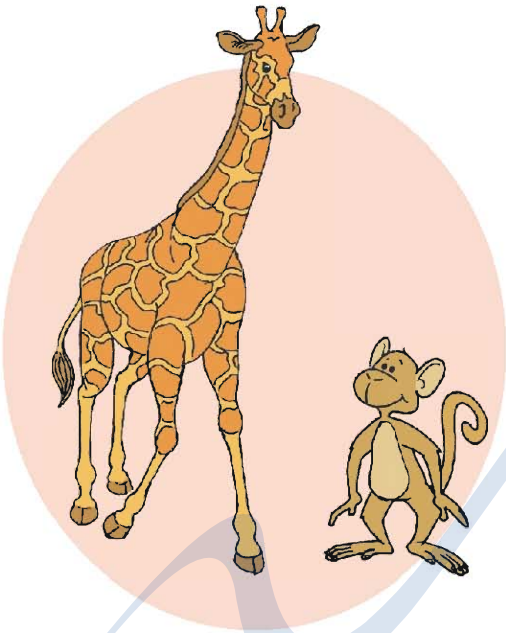

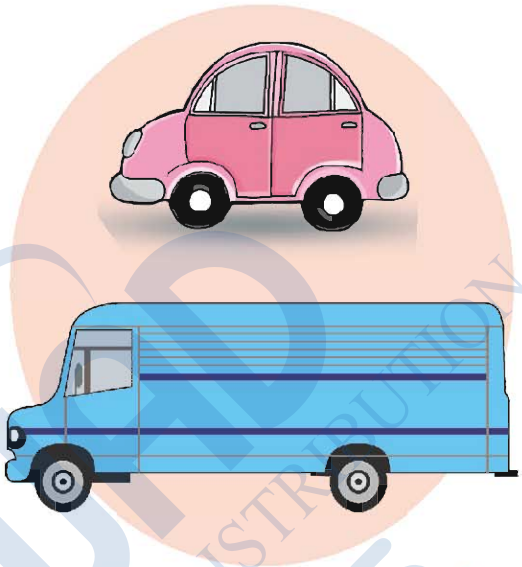

أضع ◯ حول الشيء القصير

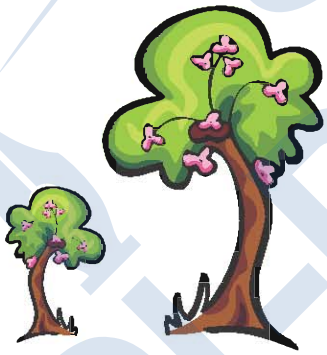

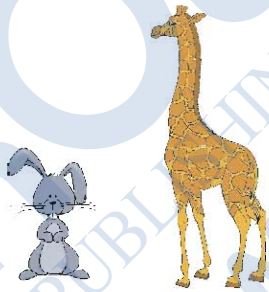

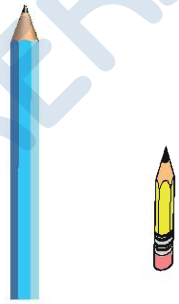

ألوّن الشيء الطويل

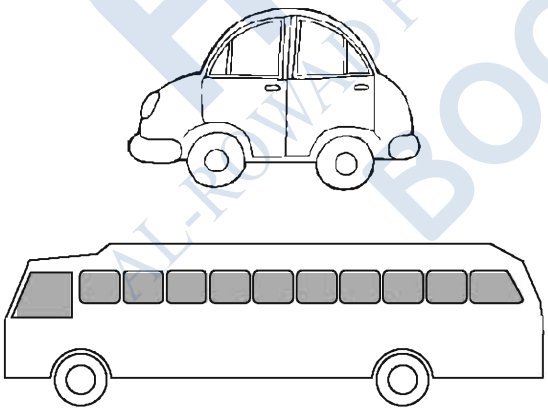

ALROWAD BOOK MAKERS
AL-ROWAD FOR PUBLISHING & DISTRIBUTION

الكبير والصغير

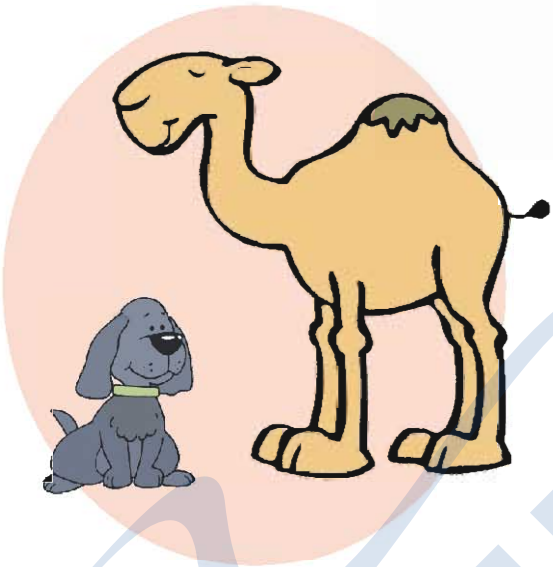

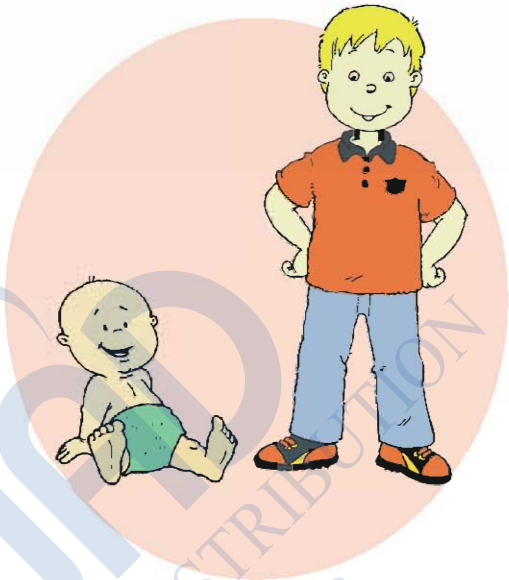

أضع ◯ حول الشيء الصغير

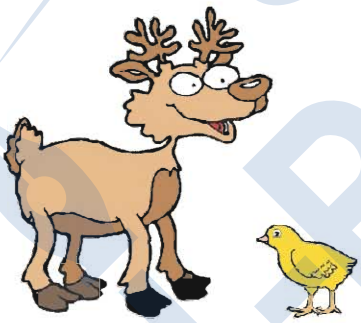

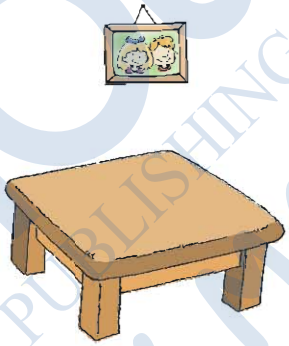

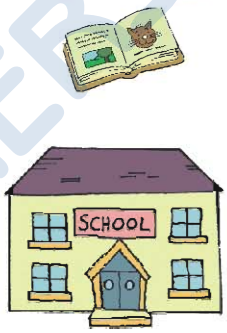

ألوّن الشيء الكبير

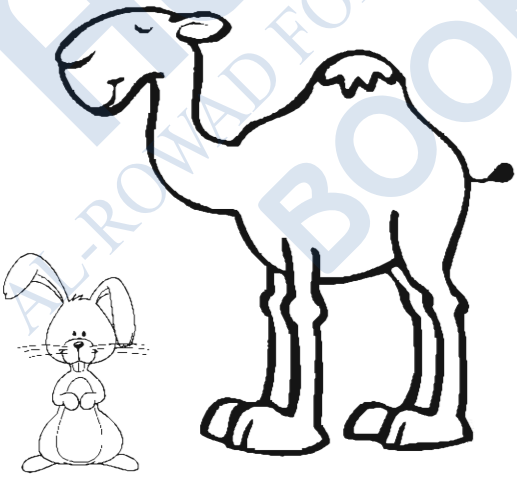

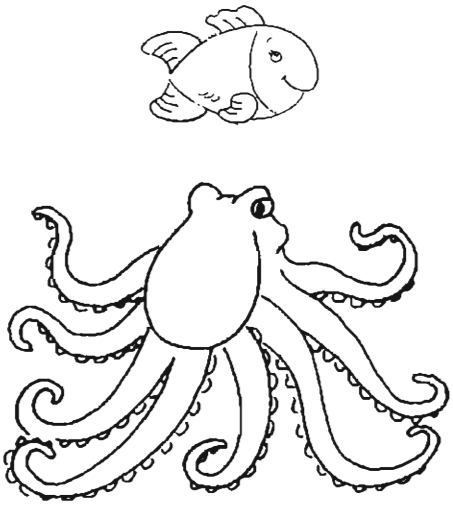

AL-ROWAD BOOK MAKERS
AL-ROWAD FOR PUBLISHING & DISTRIBUTION

الخفيف والثقيل

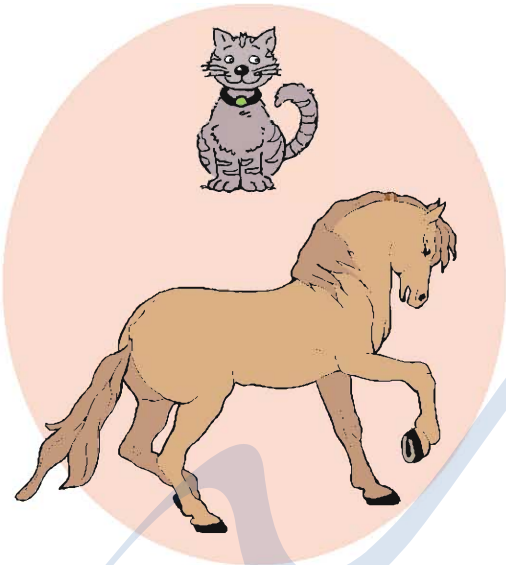

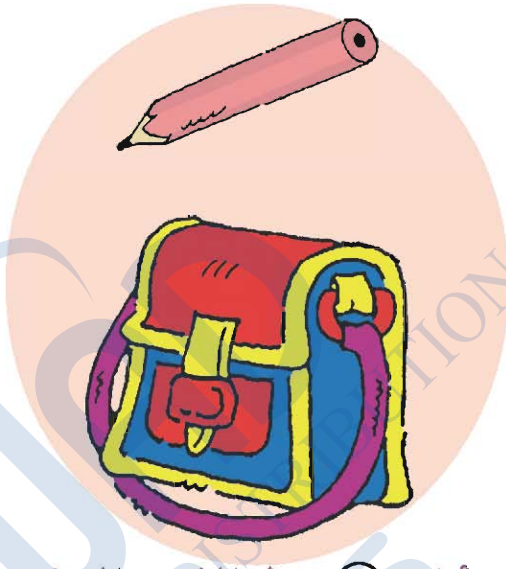

أضع ◯ حول الشيء الخفيف

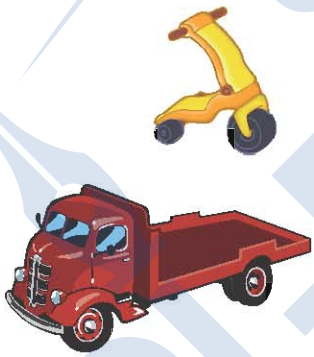

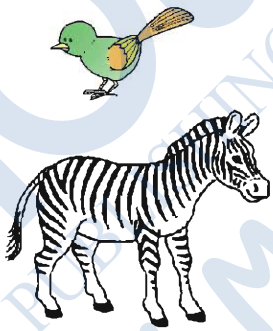

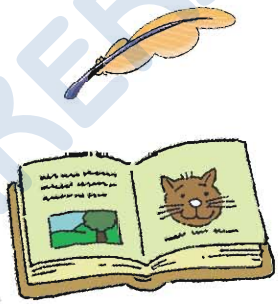

ألوّن الشيء الثقيل

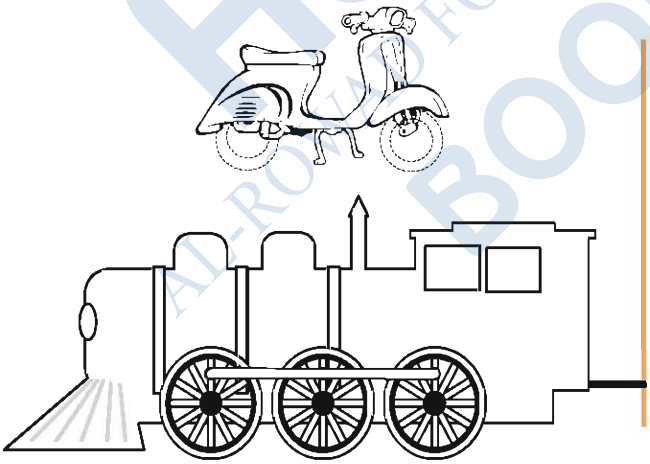

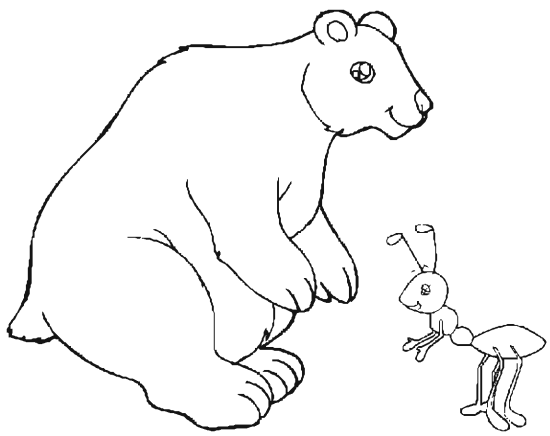

AL-ROUAD PUBLISHING & DISTRIBUTION
AL-ROUAD FOR PUBLISHING & DISTRIBUTION
BOOK MAKERS

أتعلم

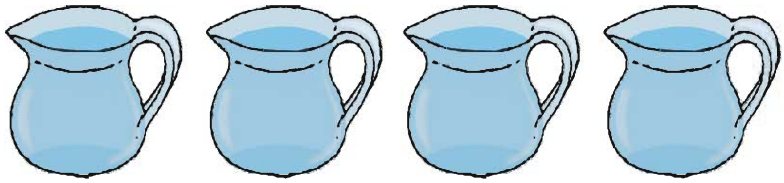

4

أربعة

أكتب

4 4 4 4 4

4	4	4	4	4	4	4
4	4	4	4	4	4	4

ألوّن

4 4 4 4

AL-ROWAD BOOK MAKERS
AL ROWAD FOR PUBLISHING & DISTRIBUTION

أتعلم

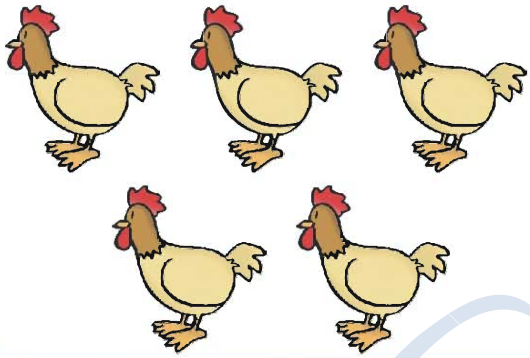

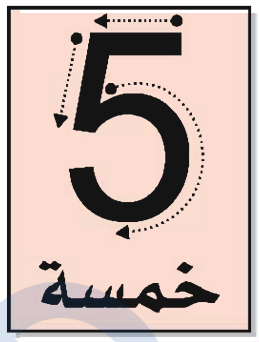

أكتب

5 5 5 5 5

5	5	5	5	5	5	5
5	5	5	5	5	5	5

ألوّن

5 5 5 5

AL-ROWAD
AL-ROWAD FOR PUBLISHING & DISTRIBUTION
BOOK MAKERS

أتعلم

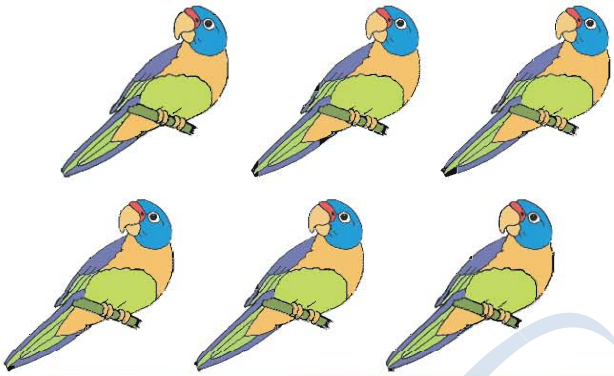

6

ستة

أكتب

6 6 6 6 6

6	6	6	6	6	6	6
6	6	6	6	6	6	6

ألوّن

6 6 6 6

AL-ROWAD BOOK MAKERS
AL-ROWAD FOR PUBLISHING & DISTRIBUTION