سلسلة الجوهرة

جوهرة الرياضيات

الثاني

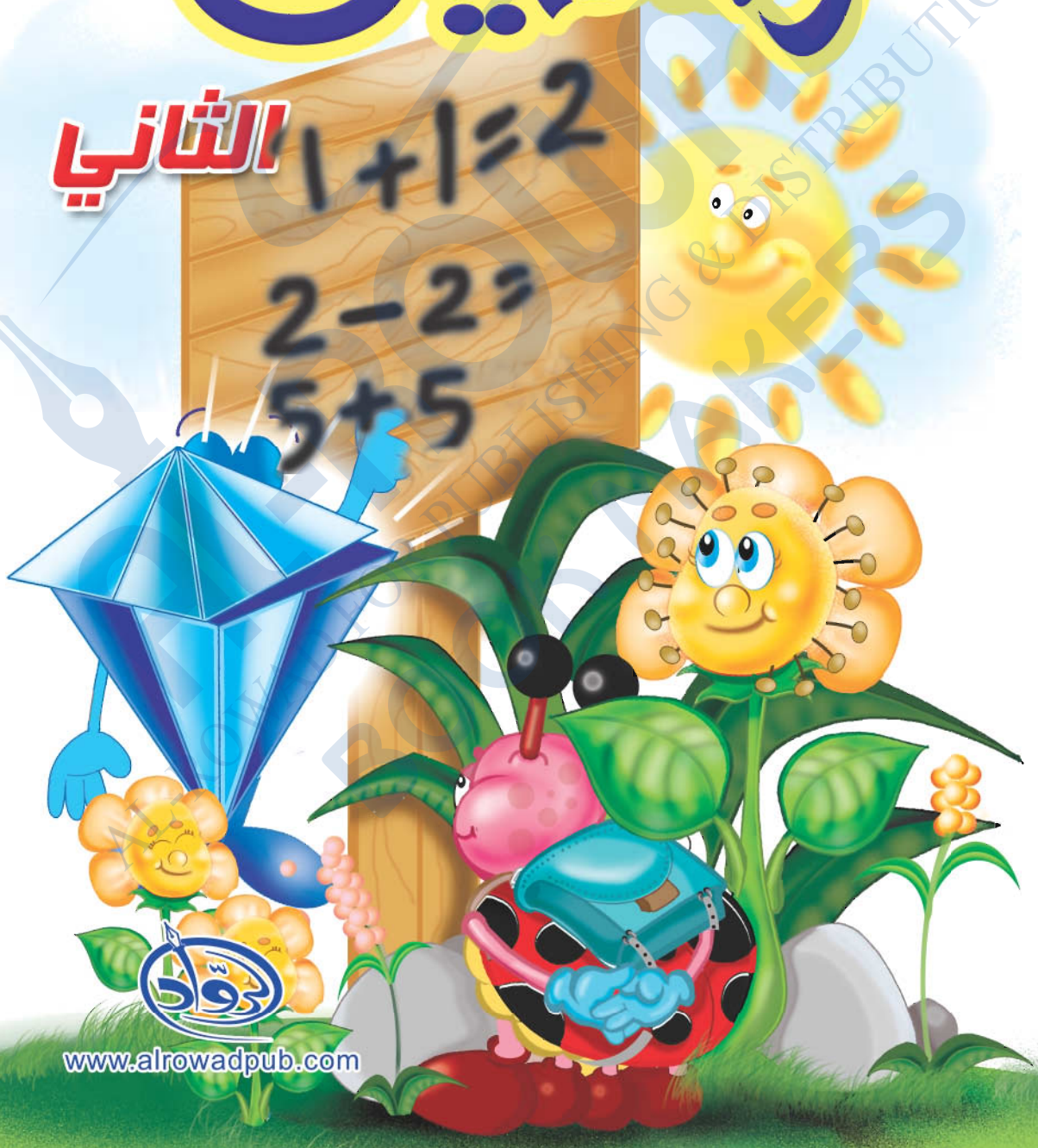

الرواد
www.alrowadpub.com

ALROWAD PUBLISHING & DISTRIBUTION

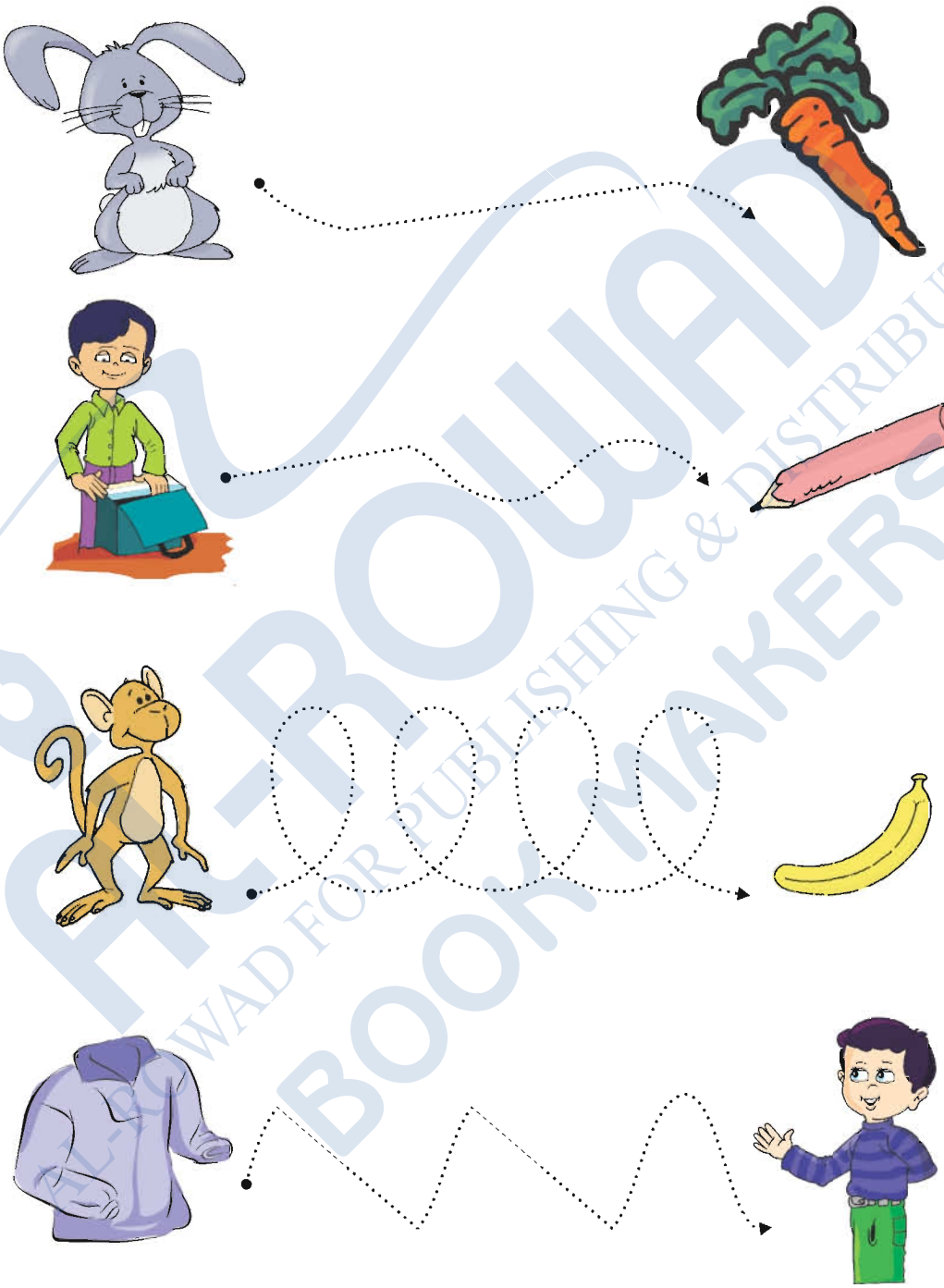

AL-ROWAD BOOK MAKERS
AL-ROWAD FOR PUBLISHING & DISTRIBUTION

الألوان

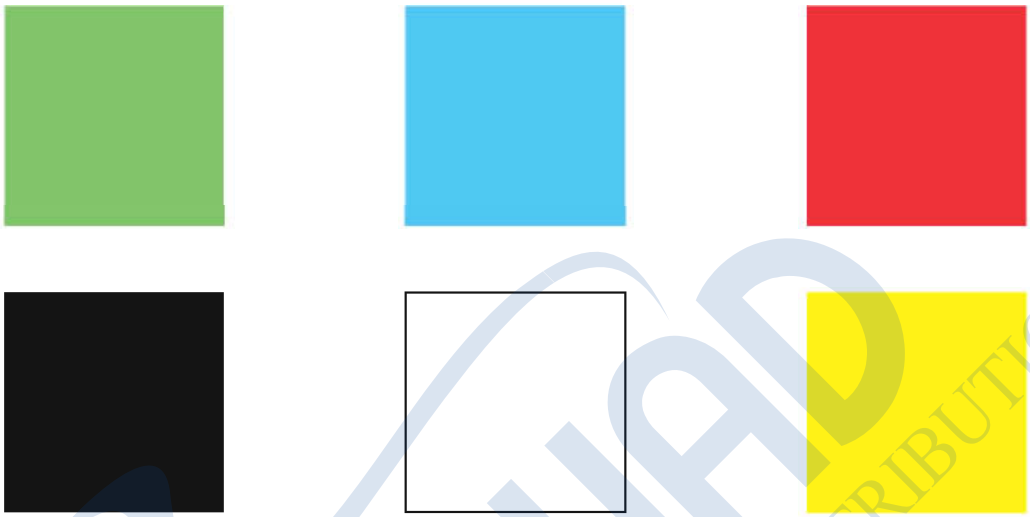

أصل

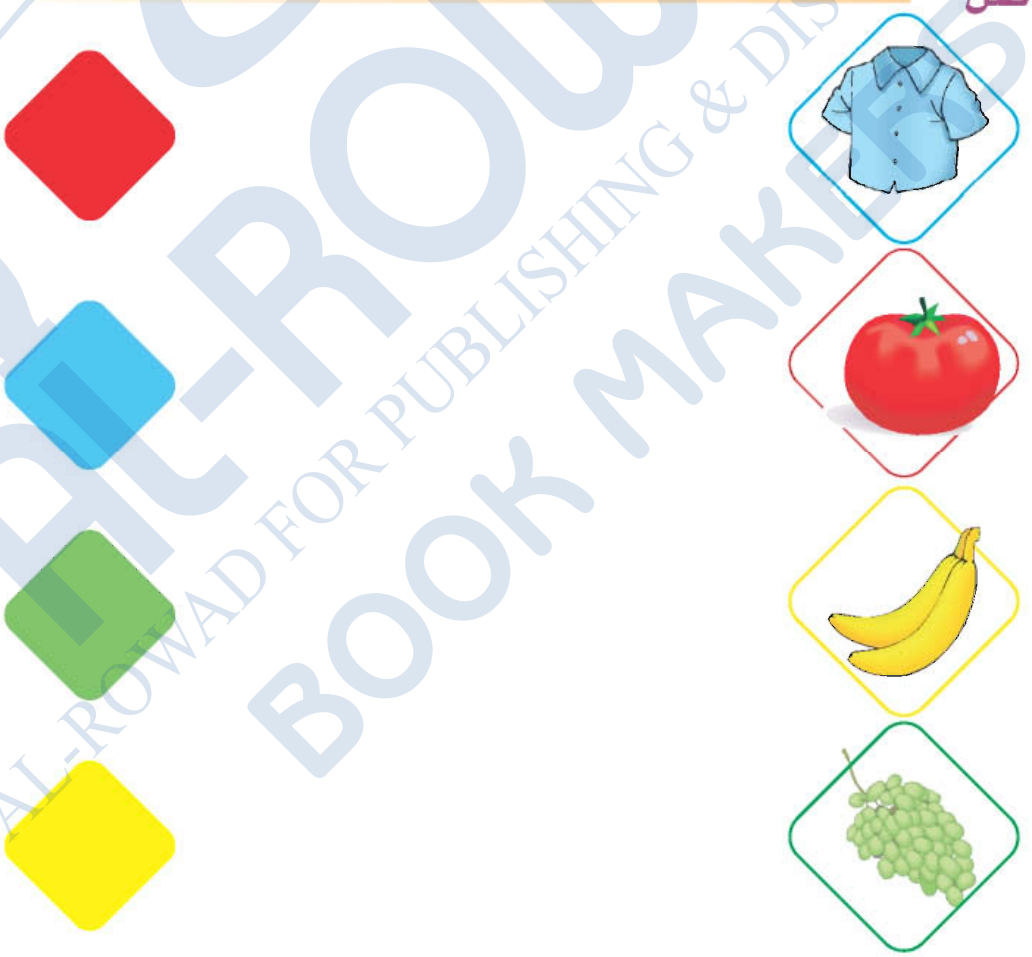

AL-ROWAD
AL-ROWAD FOR PUBLISHING & DISTRIBUTION
BOOK MAKERS

الأشكال

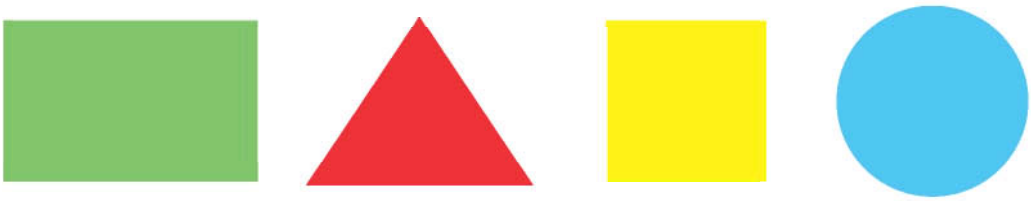

ألوّن

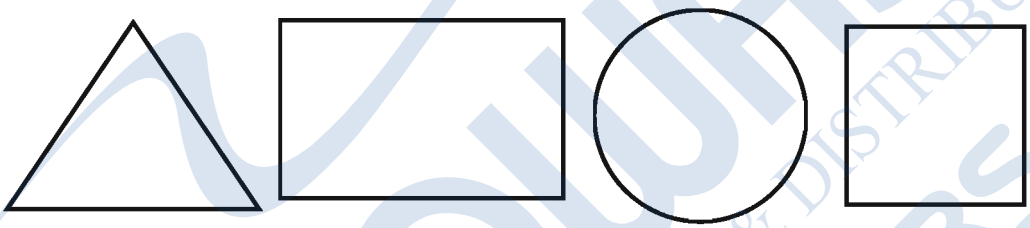

ألوّن

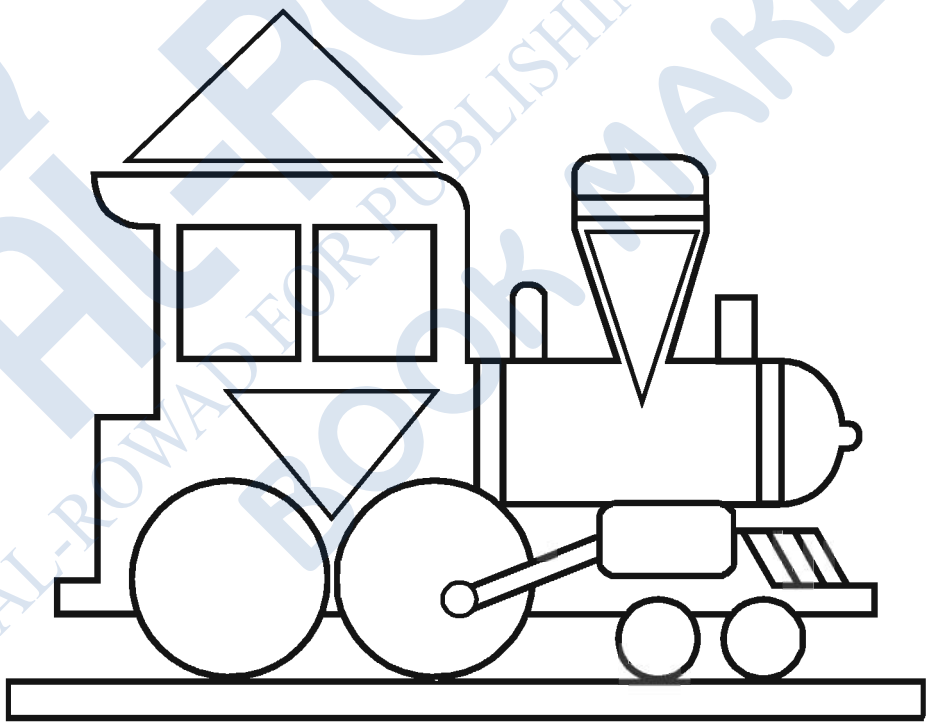

AL-ROWAD BOOK MAKERS
AL-ROWAD FOR PUBLISHING & DISTRIBUTION

أضع ◯ حول الشكل المشابه

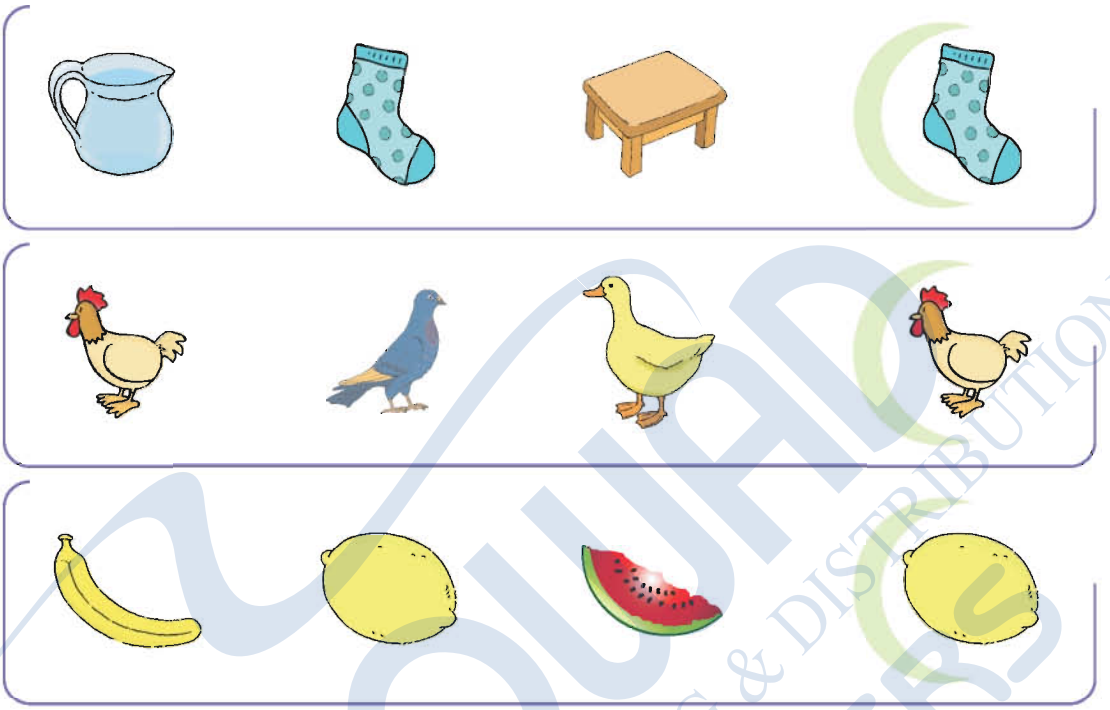

أضع ◯ حول الشكل المختلف

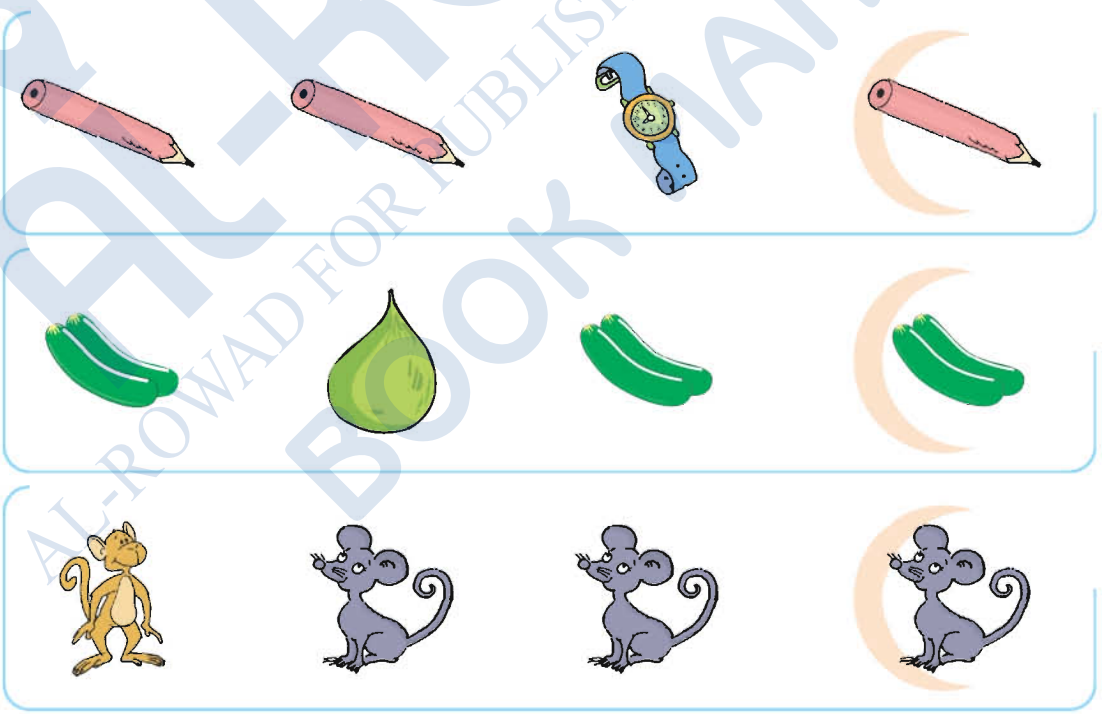

AL-ROWAD AL-ROWAD FOR PUBLISHING & DISTRIBUTION BOOK MARKERS

أتعلم

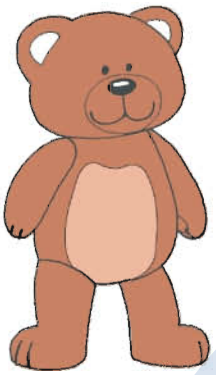

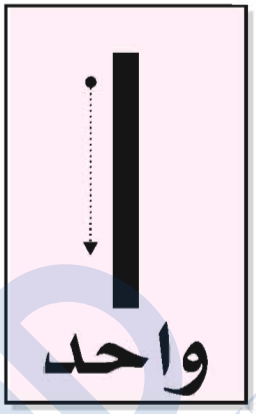

أكتب

ألوّن

AL-ROWAD BOOK MAKERS
AL-ROWAD FOR PUBLISHING & DISTRIBUTION

أتعلم

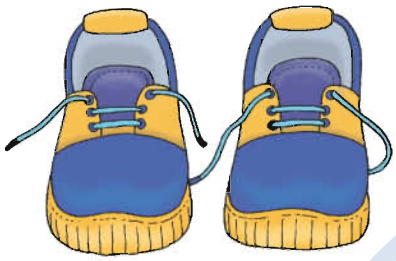

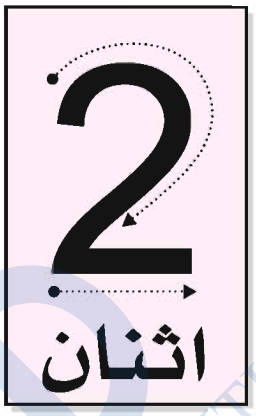

أكتب

2 2 2 2

2	2	2	2	2	2	2
2	2	2	2	2	2	2

ألوّن

2 2 2 2

AL-ROWAD BOOK MAKERS
AL-ROWAD FOR PUBLISHING & DISTRIBUTION

أتعلم

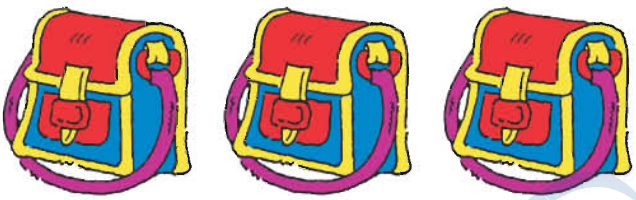

3

ثلاثة

أكتب

3 3 3 3

3	3	3	3	3	3	3
3	3	3	3	3	3	3

ألوّن

3 3 3 3

AL-ROUAD BOOK MAKERS
AL-ROWAD FOR PUBLISHING & DISTRIBUTION

أكتب العدد المناسب أسفل الصورة

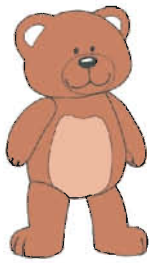

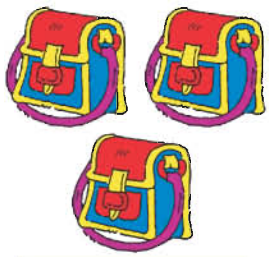

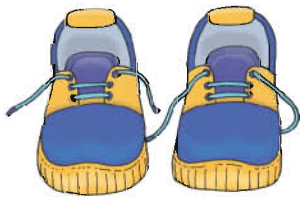

أكتب

1

2

3

أضع ◯ حول الرقم الصحيح

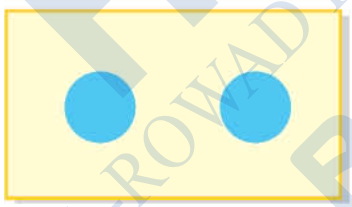

3 2 1

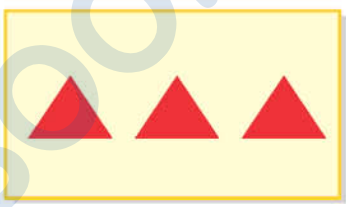

3 2 1

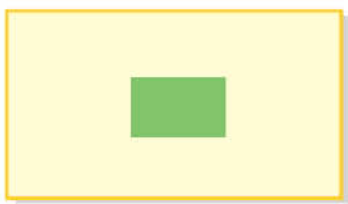

3 2 1

AL-ROWAD BOOK MAKERS
AL-ROWAD FOR PUBLISHING & DISTRIBUTION

أوصل

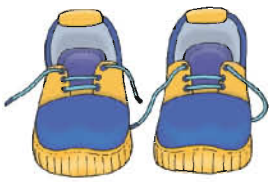

1

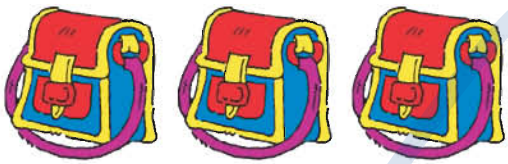

2

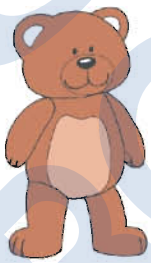

3

أكمل

	2	

		1

ألوّن

3 2 1

AL-ROWAD BOOK MAKERS
AL-ROWAD FOR PUBLISHING & DISTRIBUTION

الطويل والقصير

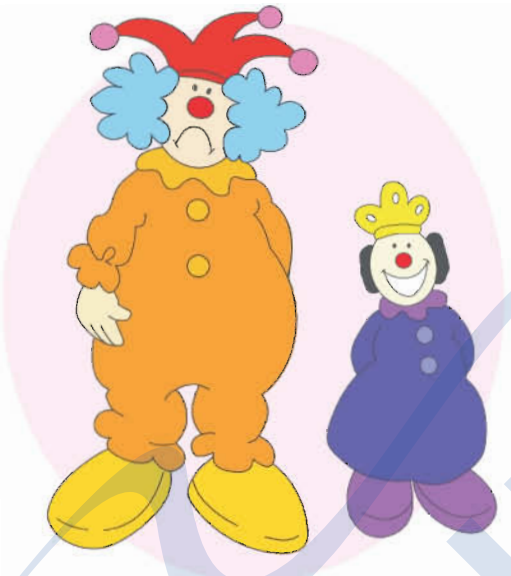

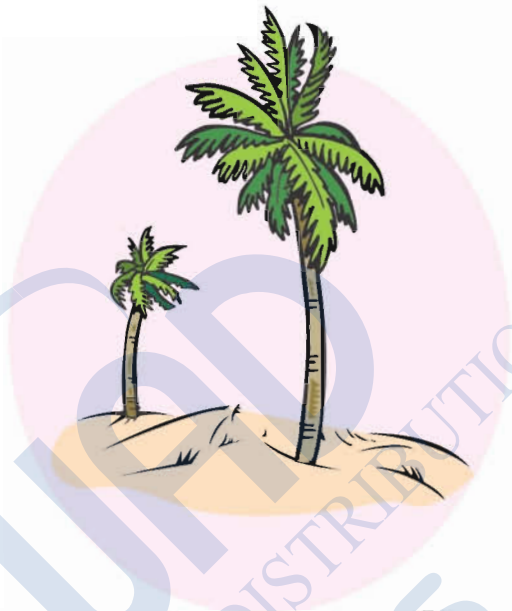

أضع ◯ حول الشيء القصير

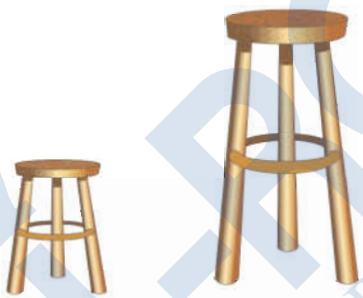

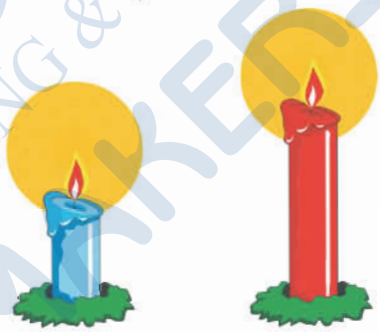

ألوّن الشيء الطويل

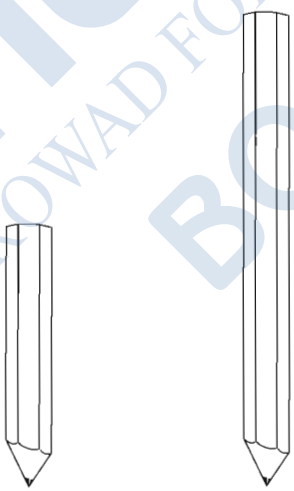

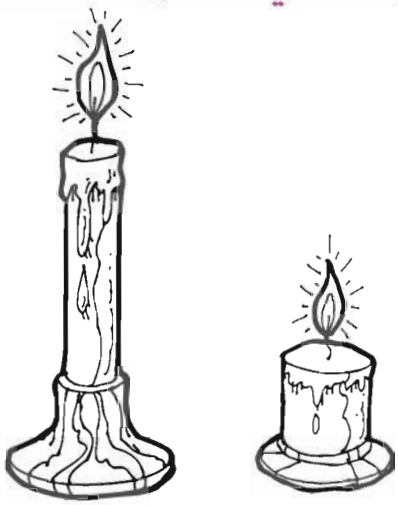

AL-ROWAD
AL-ROWAD FOR PUBLISHING & DISTRIBUTION
BOOK MARKERS

الكبير والصغير

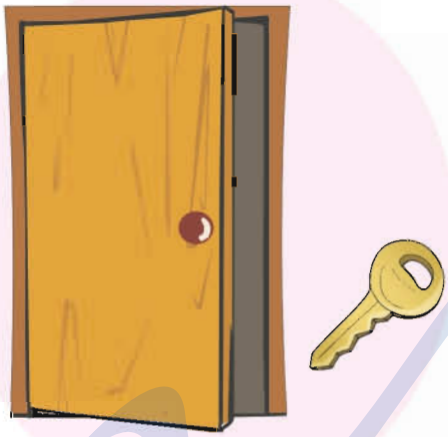

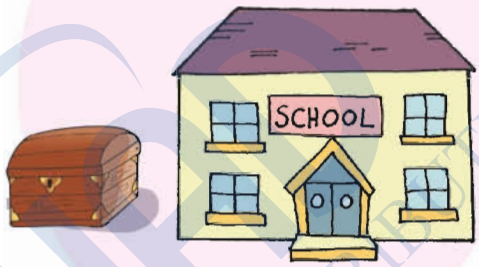

أضع ◯ حول الشيء الصغير

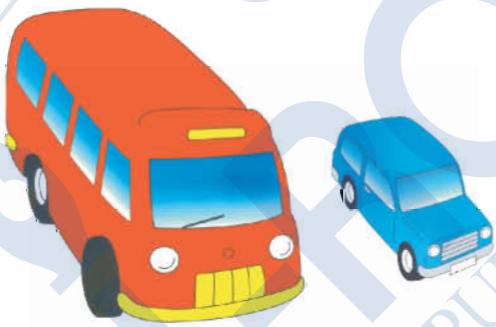

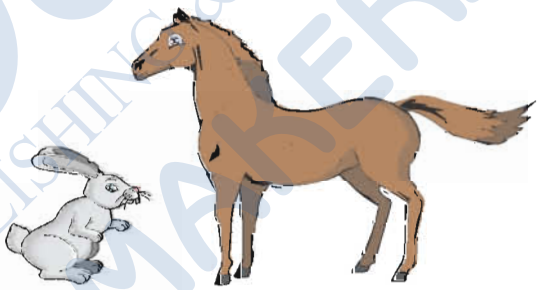

ألوّن الشيء الكبير

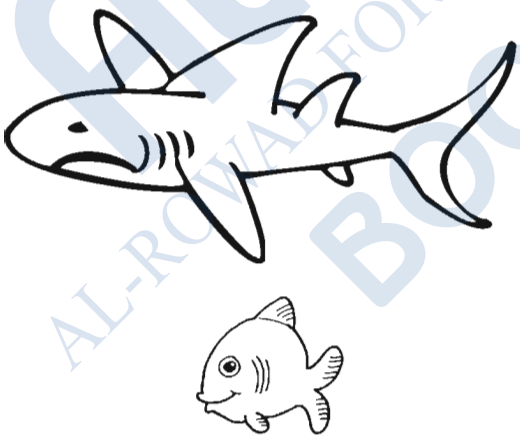

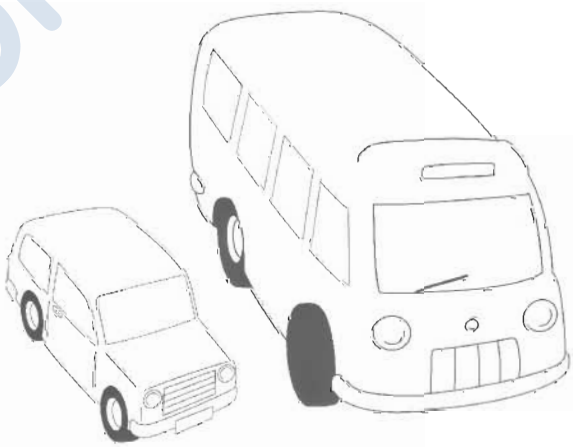

AL-ROWAD GROUP
AL-ROWAD FOR PUBLISHING & DISTRIBUTION
BOOK MAKERS

الخفيف والثقيل

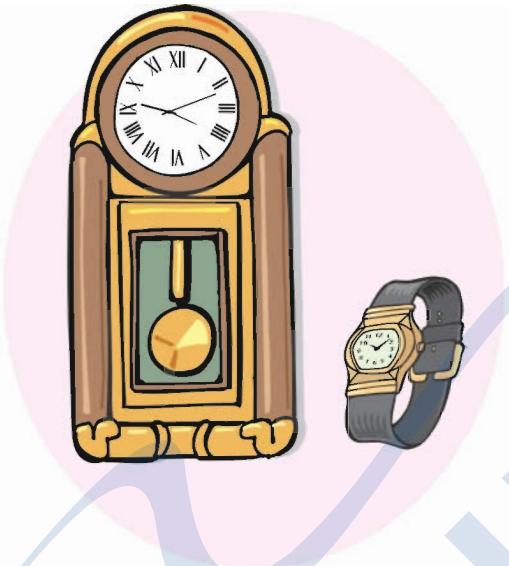

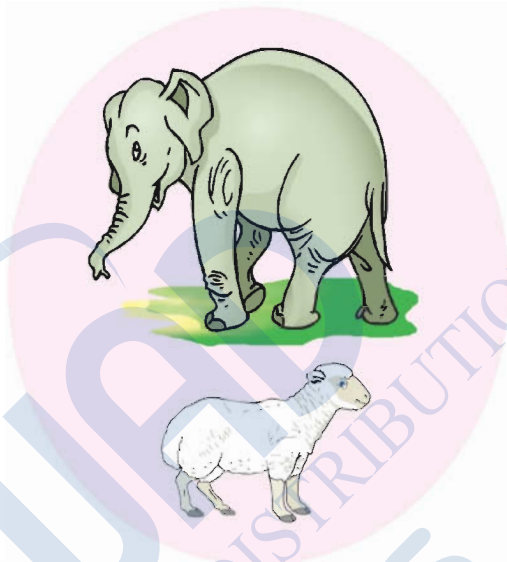

أضع ◯ حول الشيء الخفيف

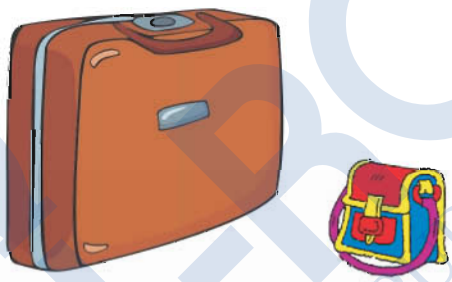

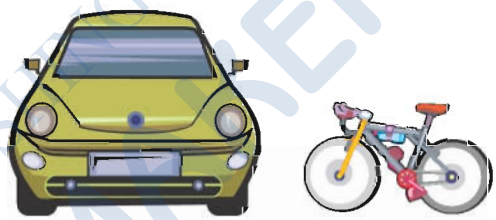

ألوّن الشيء الثقيل

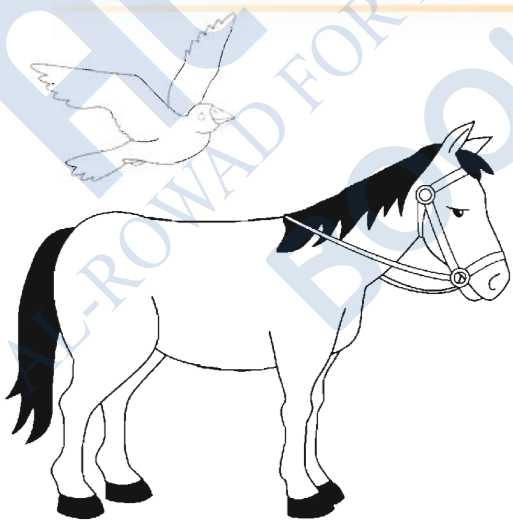

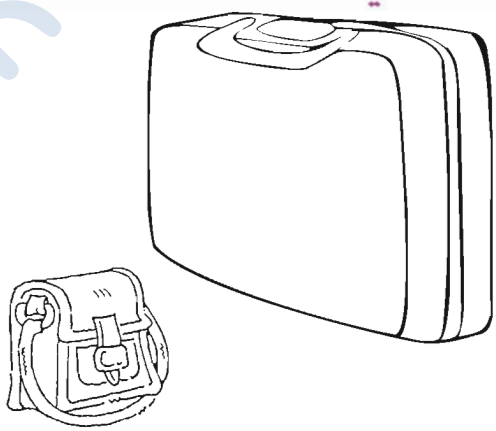

AL-ROWAD FOR PUBLISHING & DISTRIBUTION
BOOK MAKERS

أتعلم

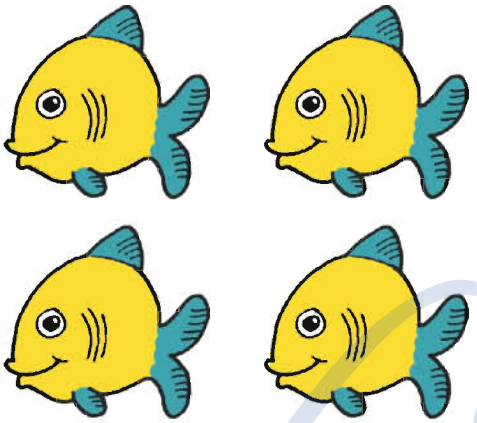

4

أربعة

أكتب

4 4 4 4

4	4	4	4	4	4	4
4	4	4	4	4	4	4

ألوّن

4 4 4 4

AL-ROWAD
AL-ROWAD FOR PUBLISHING & DISTRIBUTION
BOOK MAKERS

أتعلم

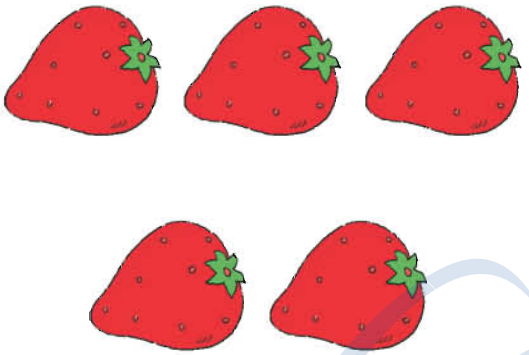

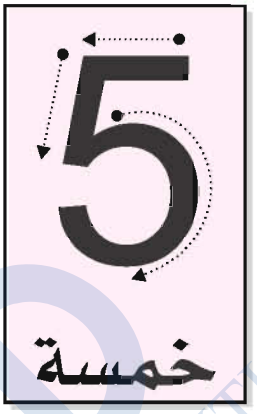

أكتب

5 5 5 5

5	5	5	5	5	5	5
5	5	5	5	5	5	5

ألوّن

5 5 5 5

AL-ROWAD BOOK MAKERS
AL-ROWAD FOR PUBLISHING & DISTRIBUTION