بستان الرياضيات

الكتاب الأول

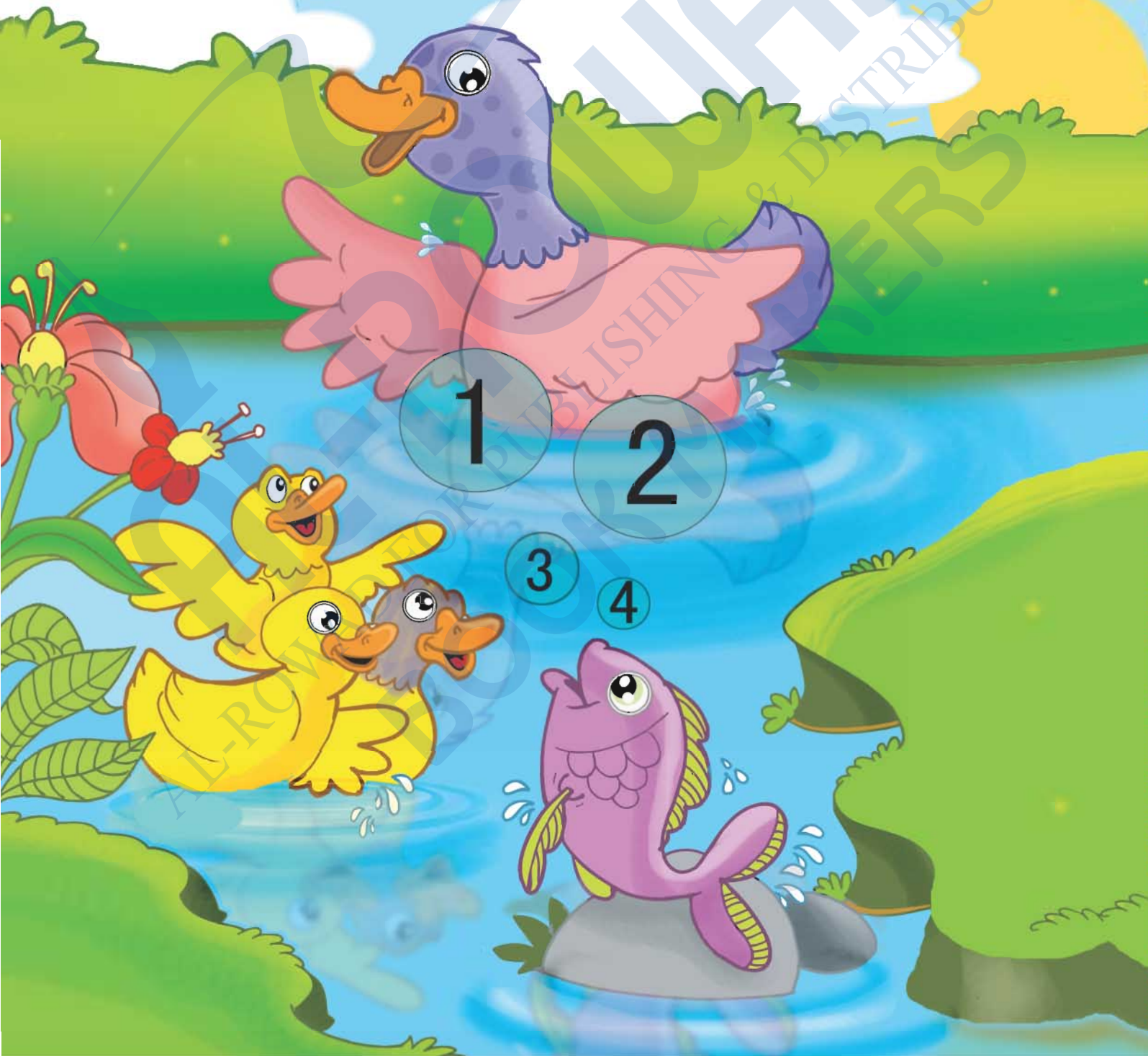

AL-ROWAD FOR PUBLISHING & DISTRIBUTION
AL-ROWAD BOOKSELLERS

وصّل :

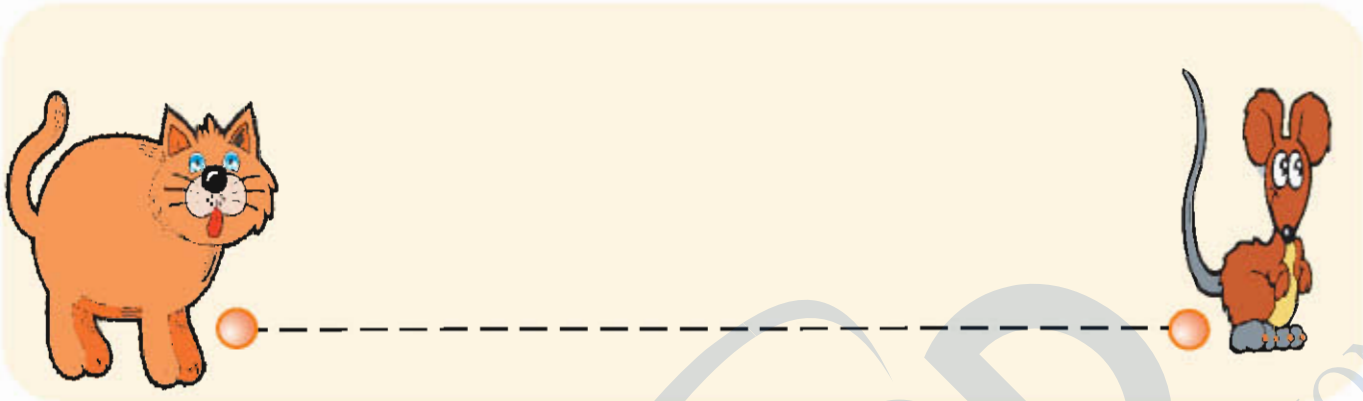

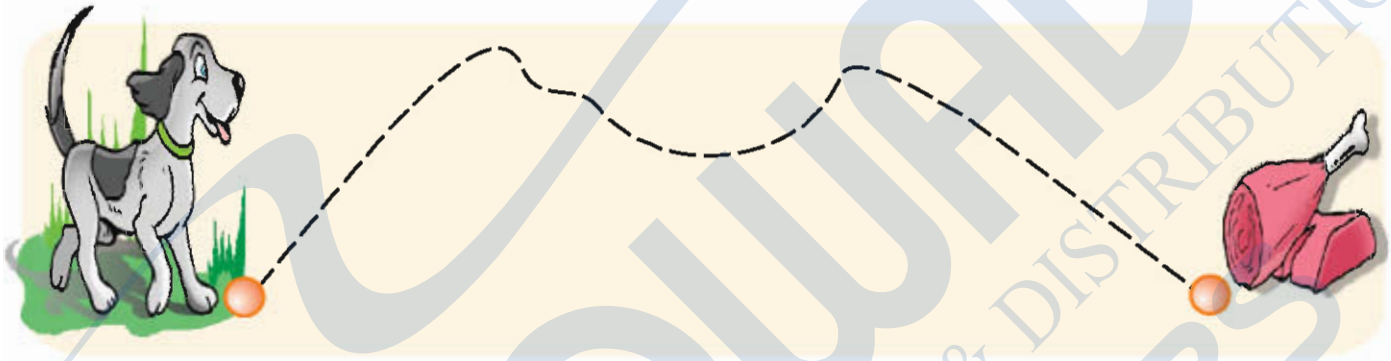

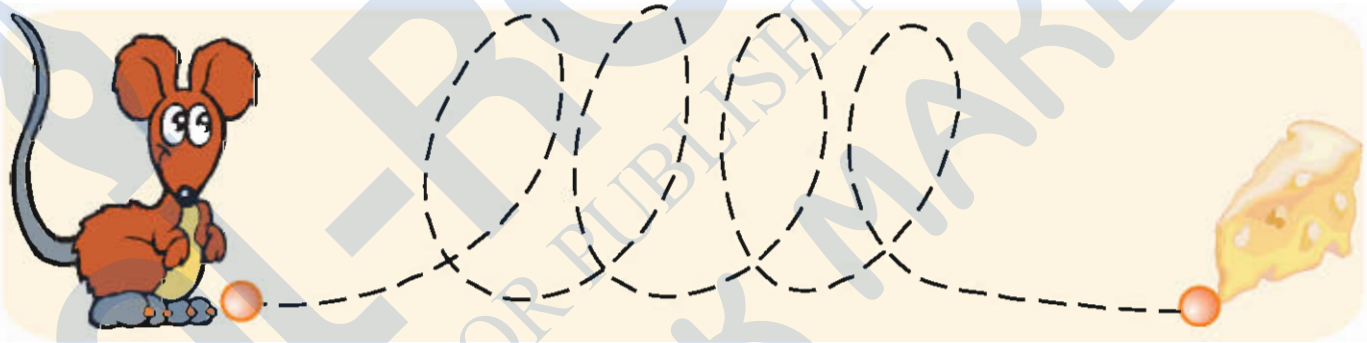

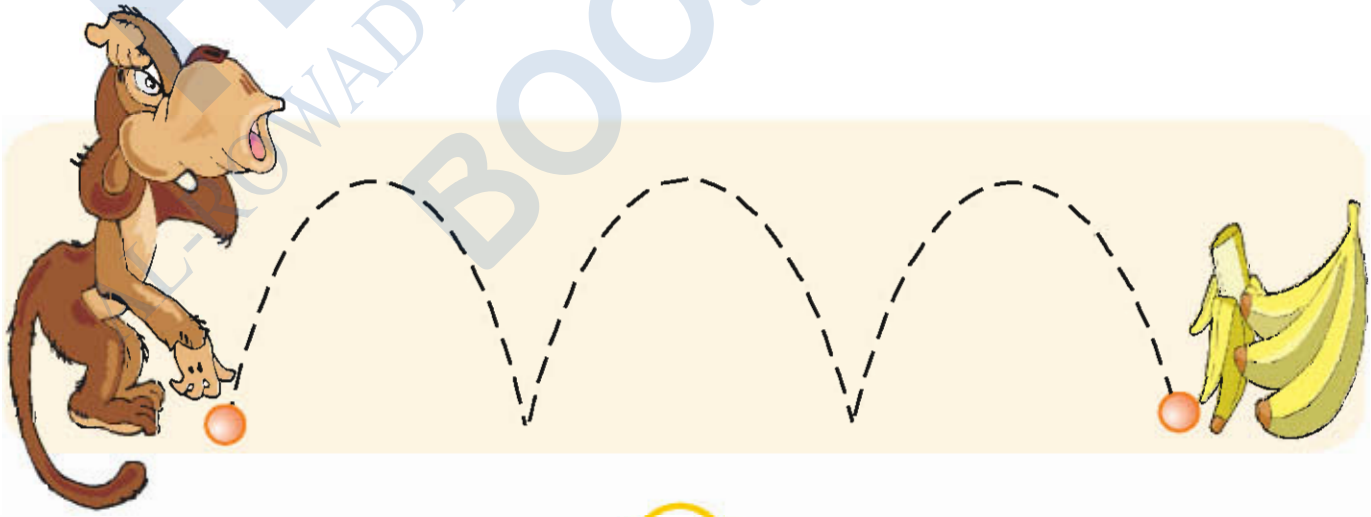

AL-ROWAD
AL-ROWAD FOR PUBLISHING & DISTRIBUTION
BOOK MAKERS

الألوان :

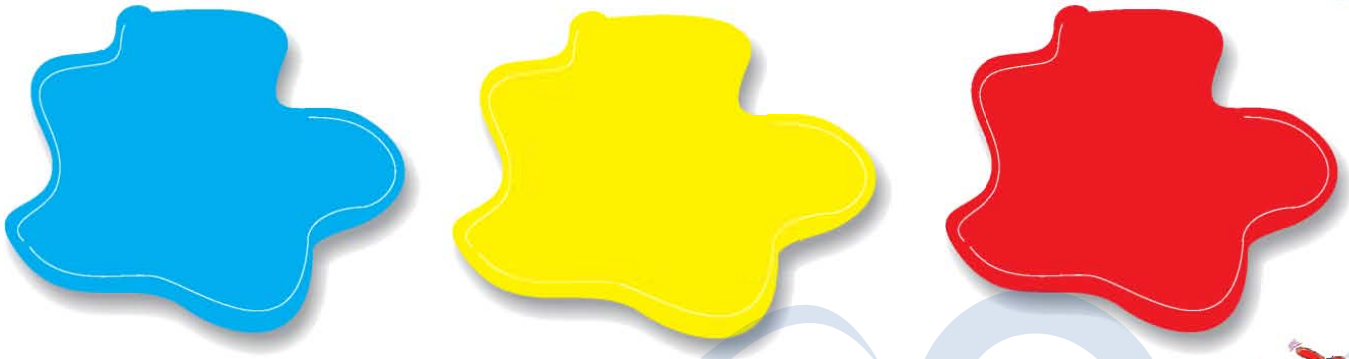

وصّـل:

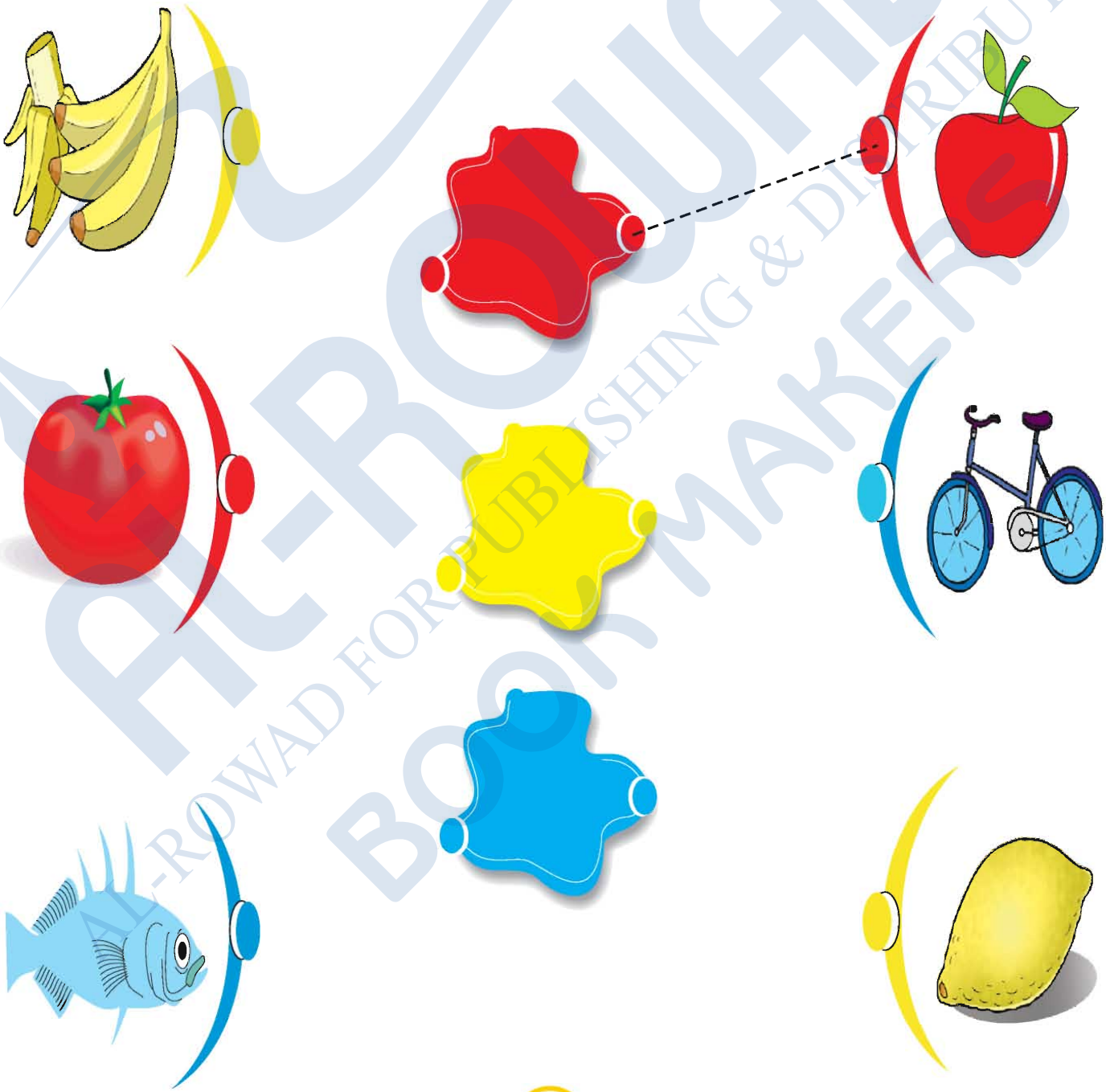

AL-ROWAD BOOK MAKERS
AL-ROWAD FOR PUBLISHING & DISTRIBUTION

الأشكال:

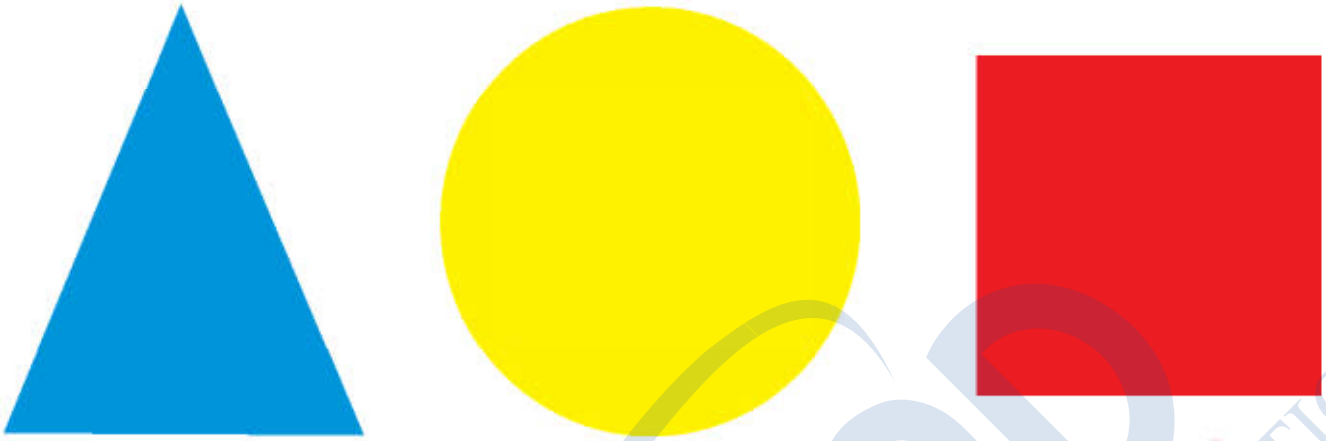

وصّل ولوّن :

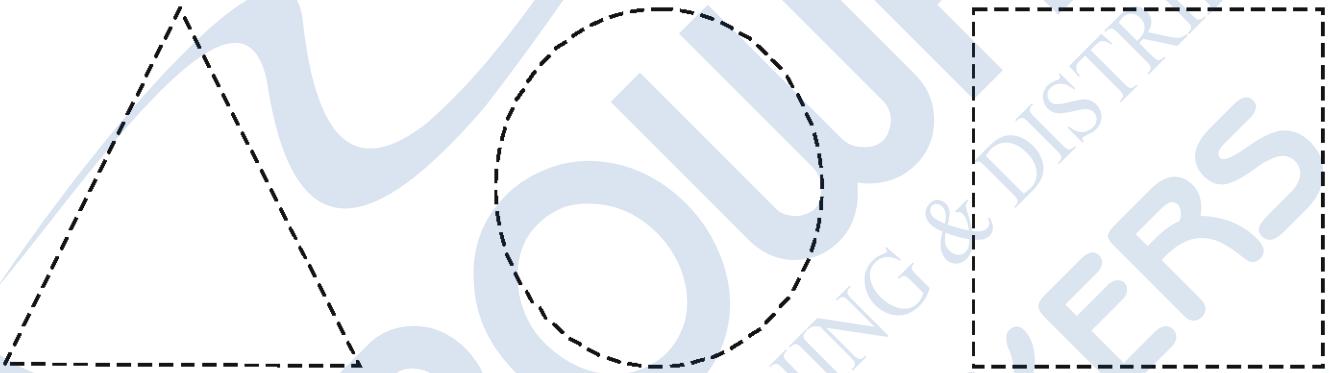

لـــوّن :

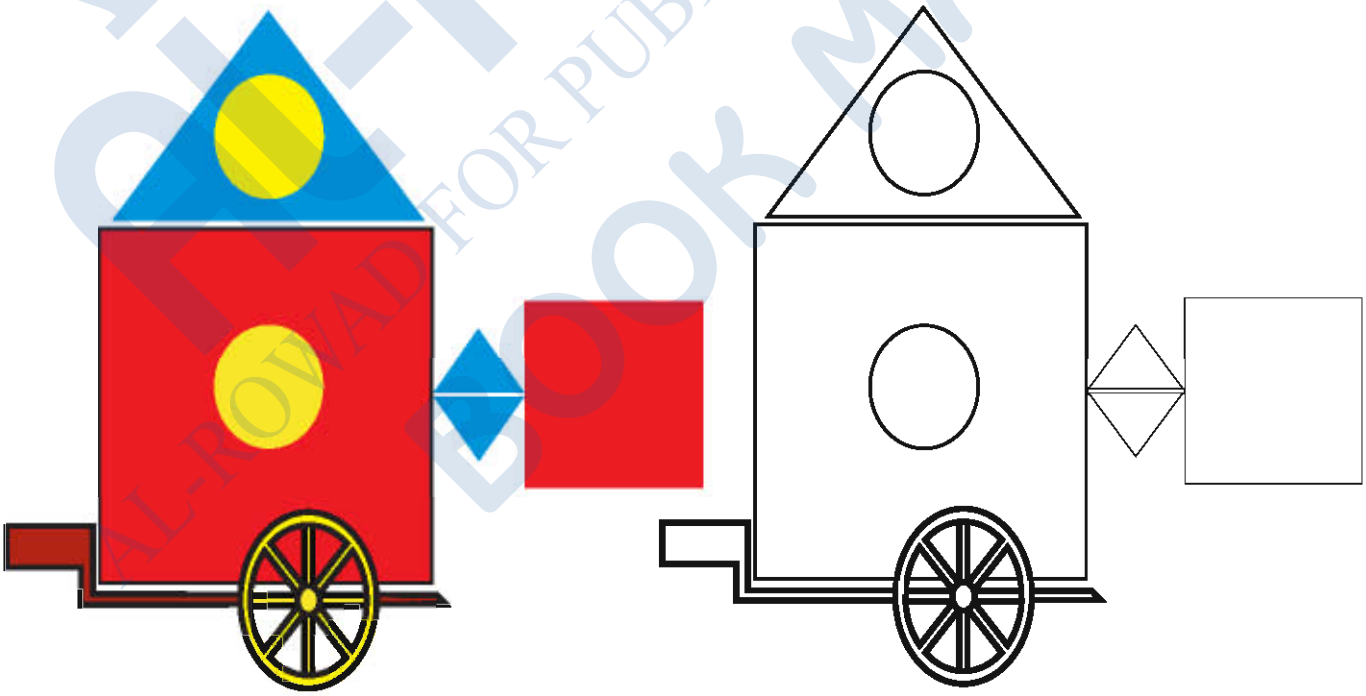

AL-ROWAD BOOK MAKERS
AL-ROWAD FOR PUBLISHING & DISTRIBUTION

التشابه:

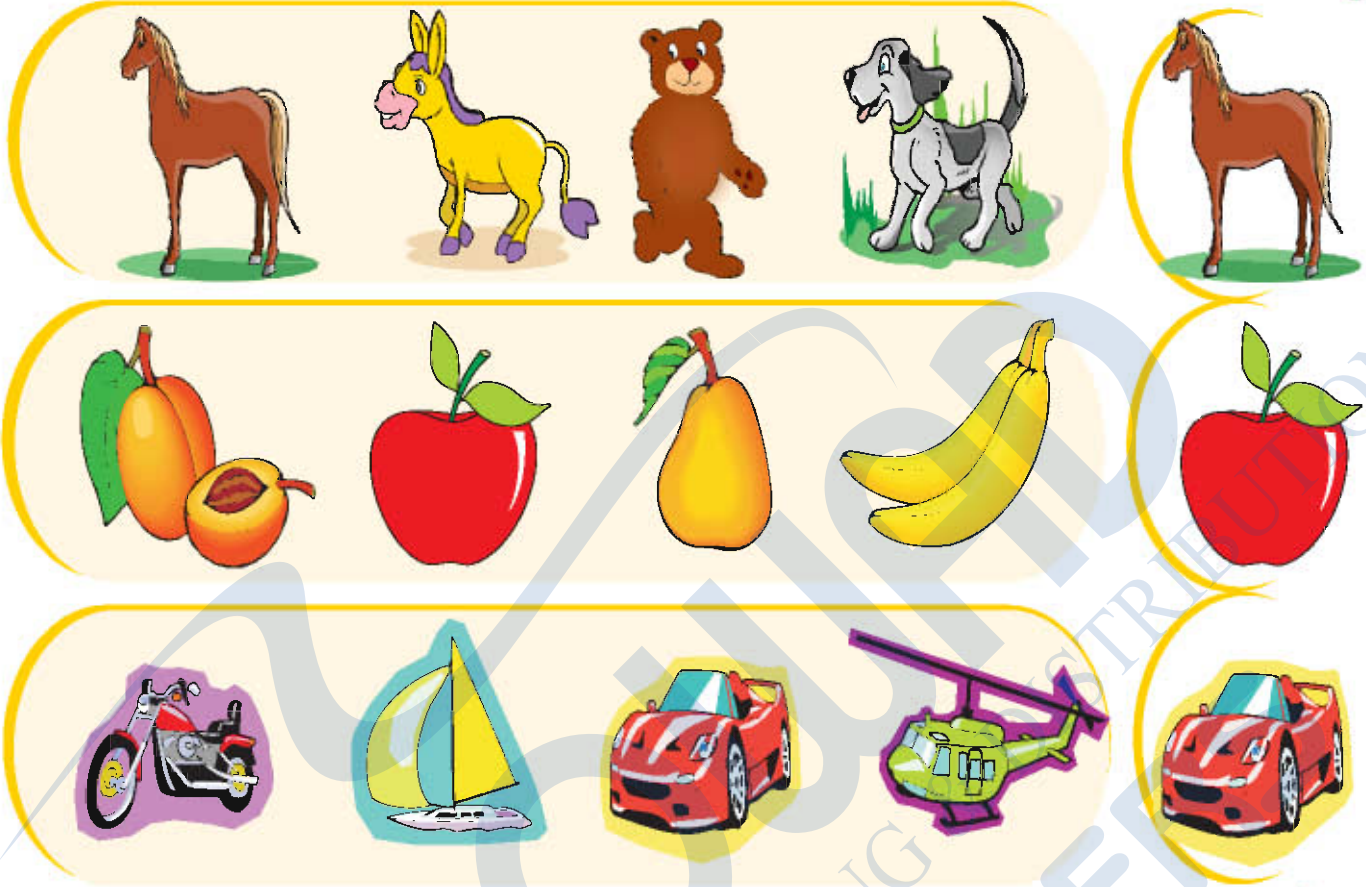

الإختلاف :

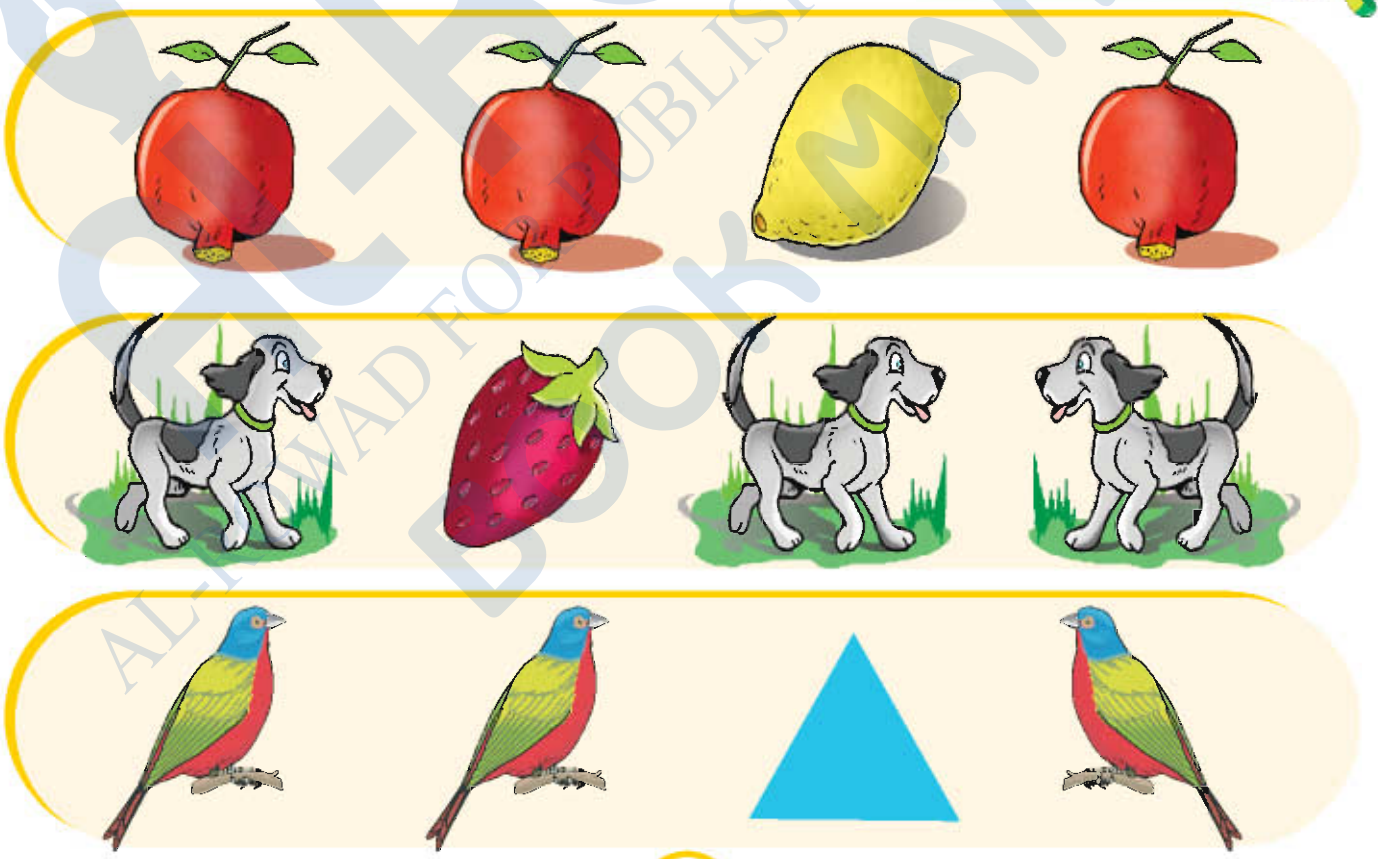

AL-RAWAD FOR PUBLISHING DISTRIBUTION
AL-RAWAD BOOK MARKET

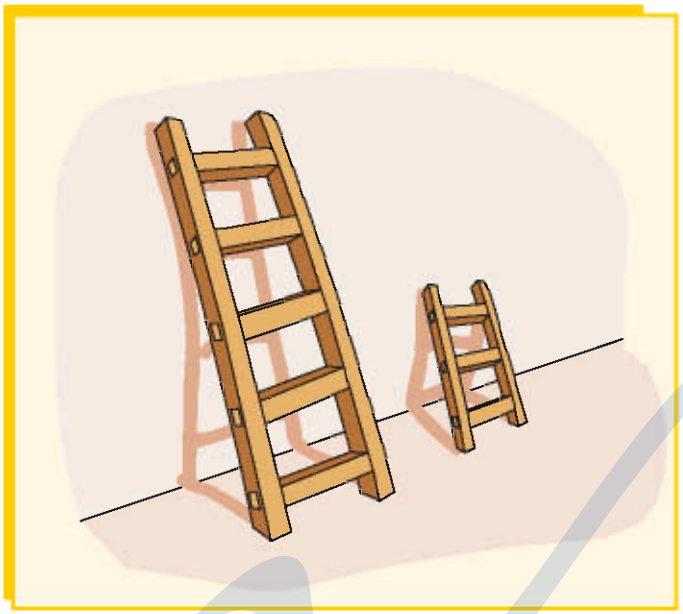

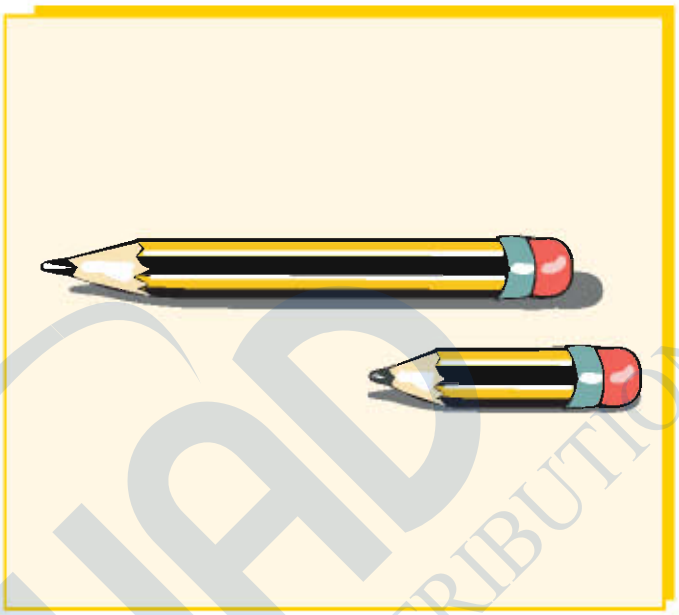

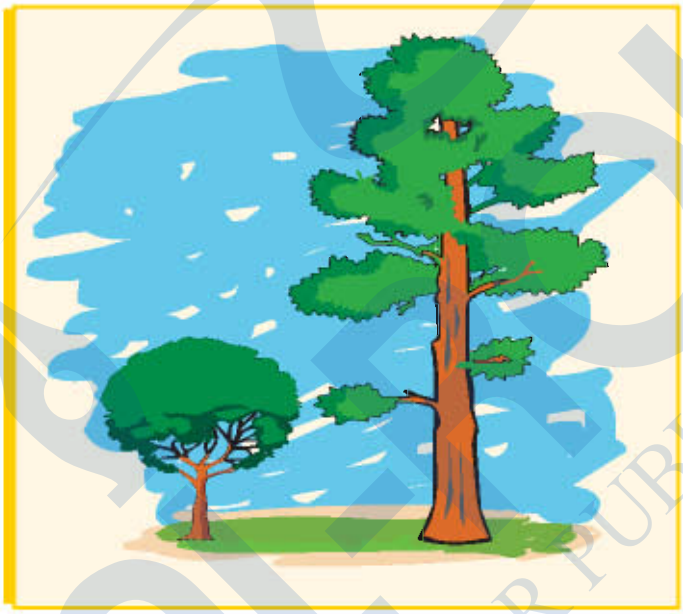

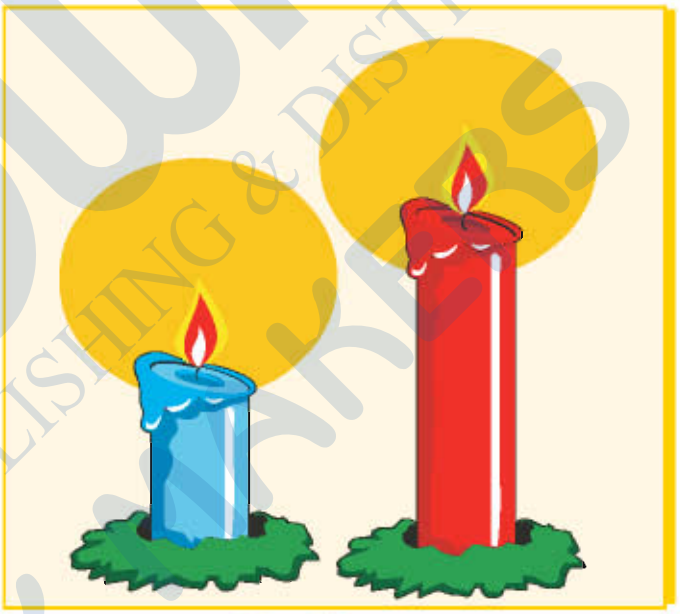

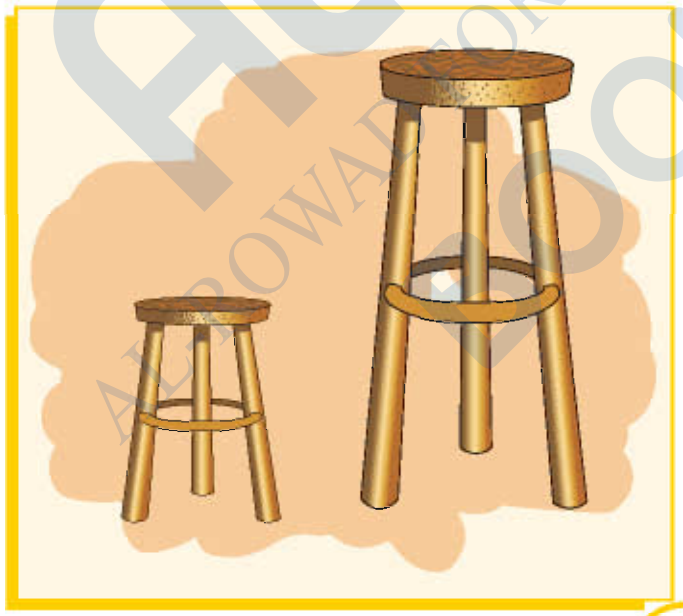

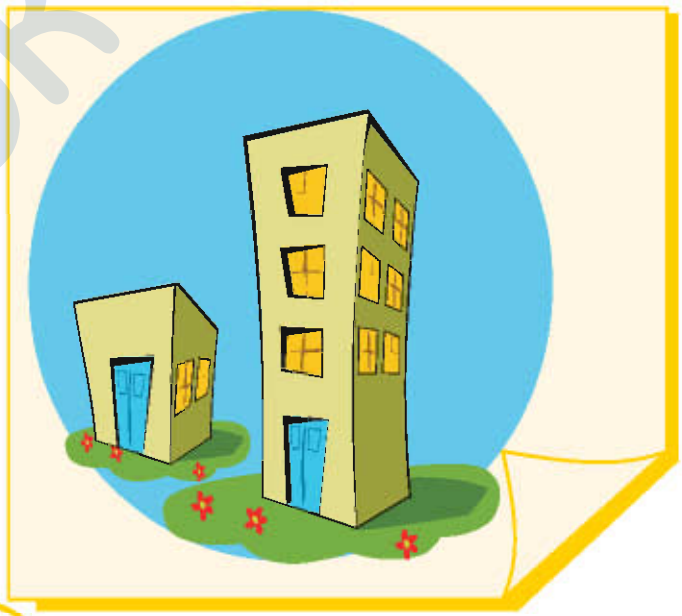

AL RAWAD BOOK MARKERS
ALRAWAD FOR PUBLISHING & DISTRIBUTION

تعلّم :

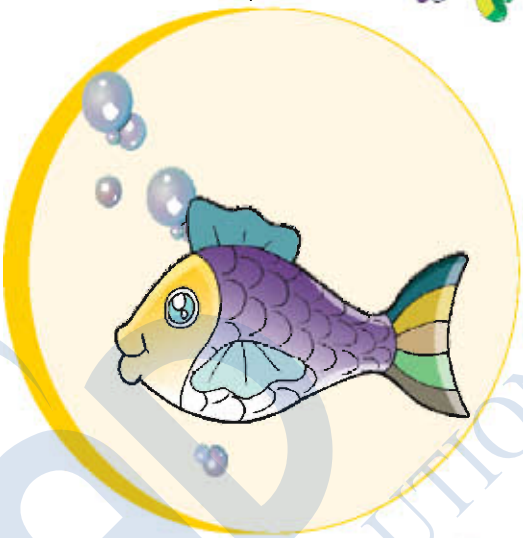

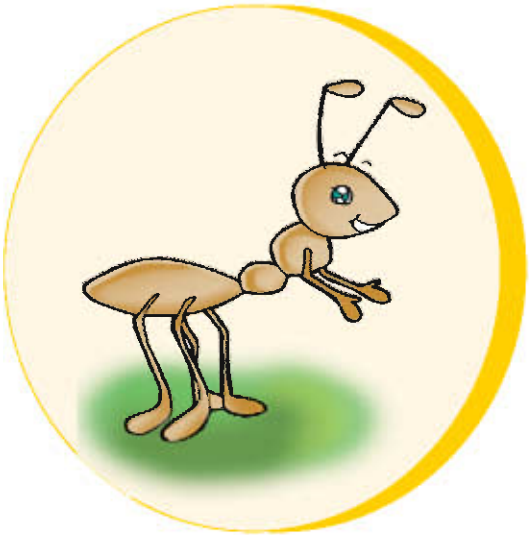

لوّن:

أكتب العدد 1 :

AL-ROWAD BOOK MAKERS
AL-ROWAD FOR PUBLISHING & DISTRIBUTION

تعلم :

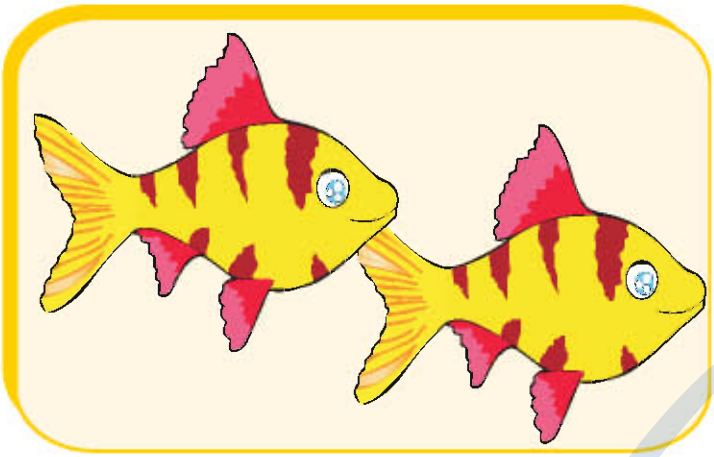

2

لوّن:

2 2 2 2

ضع ◯ حول الصورة التي تحتوي عنصرين :

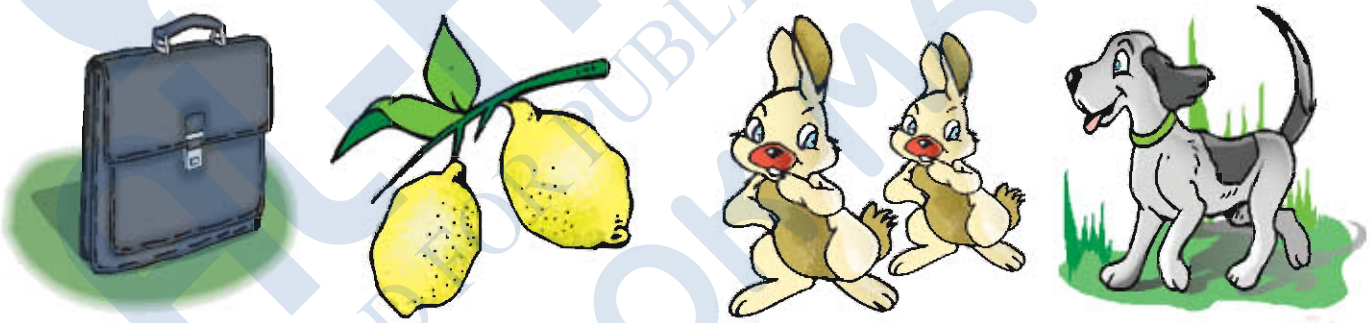

لوّن ◯ أسفل الصورة التي تحتوي عنصرين :

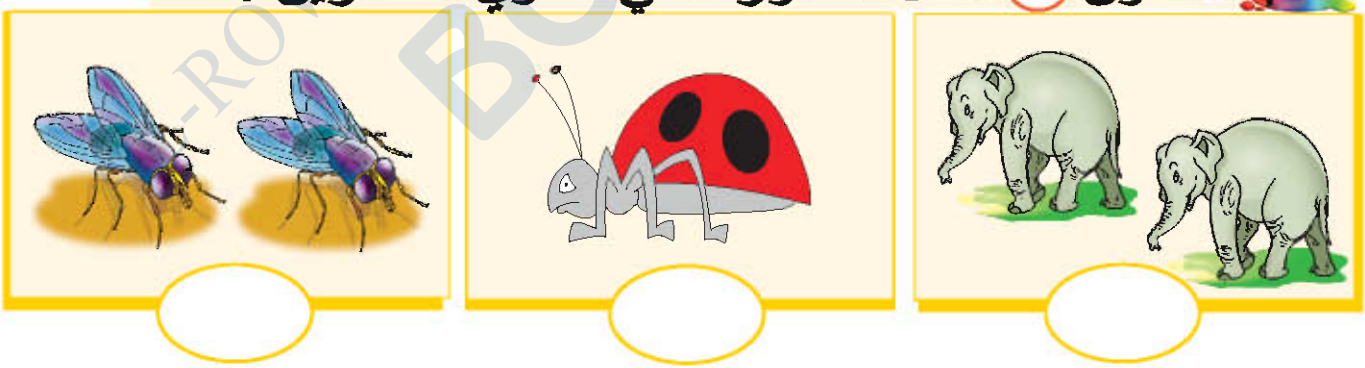

AL-ROWAD FOR PUBLISHING & DISTRIBUTION
BOOKMAKERS

أكتب العدد 2 :

2	2	2	2	2	2	2
2	2	2	2	2	2	2
2						
2						
2						
2						

ضع ◯ حول العدد المناسب:

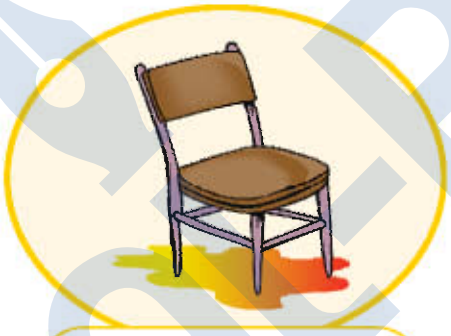

2 1

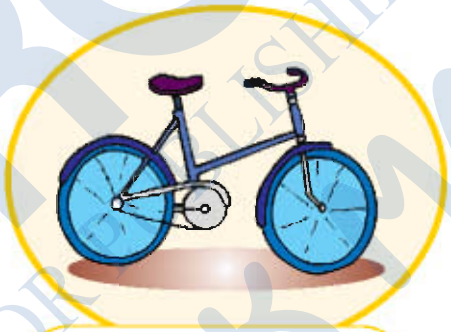

2 1

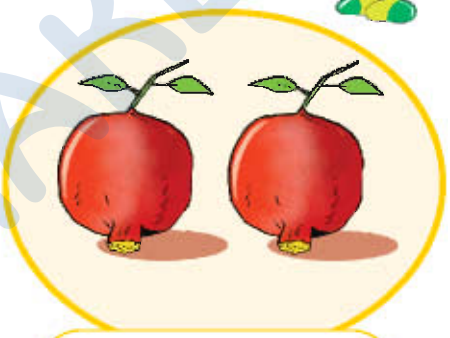

2 1

أكتب العدد المناسب :

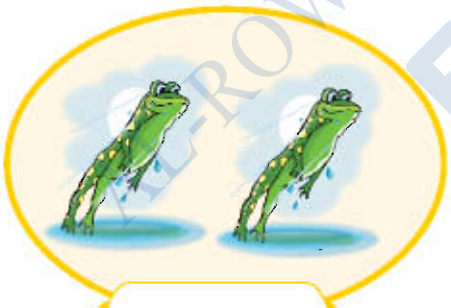

.....

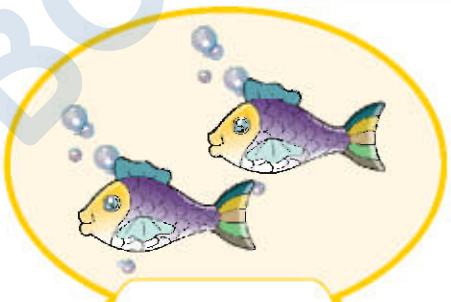

.....

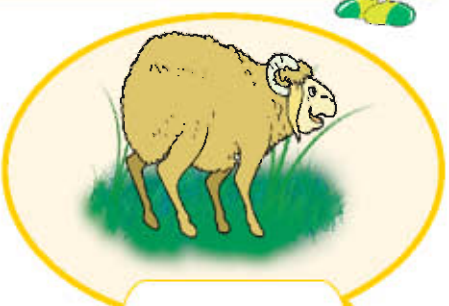

.....

AL-ROWAD PUBLISHING & DISTRIBUTION FOR BOOKMAKERS

تعلم :

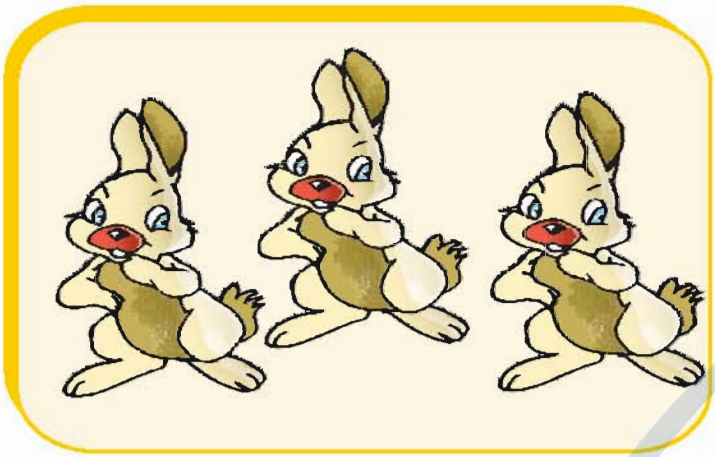

3

لوّن:

3 3 3 3

ضع ◯ حول الصورة التي تحتوي على 3 عناصر :

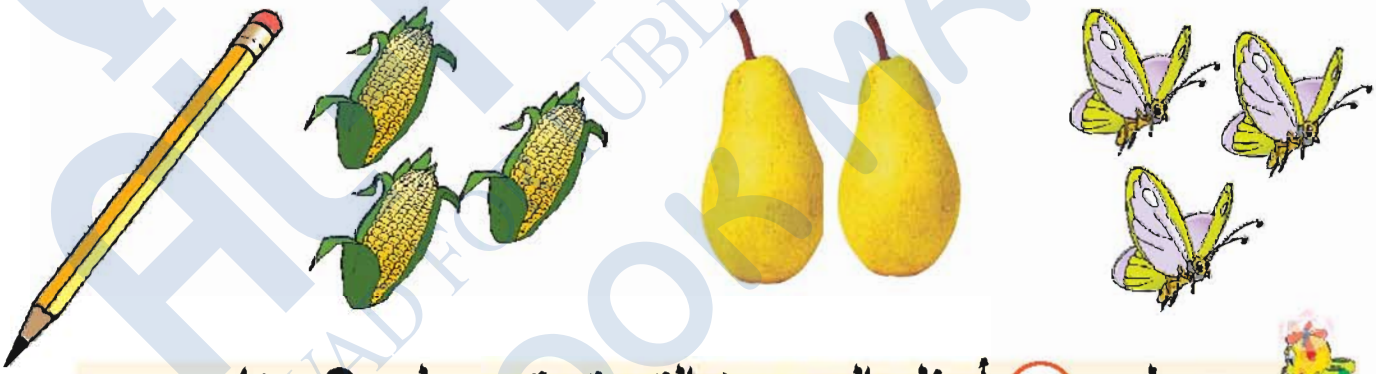

لون ◯ أسفل الصورة التي تحتوي على 3 عناصر :

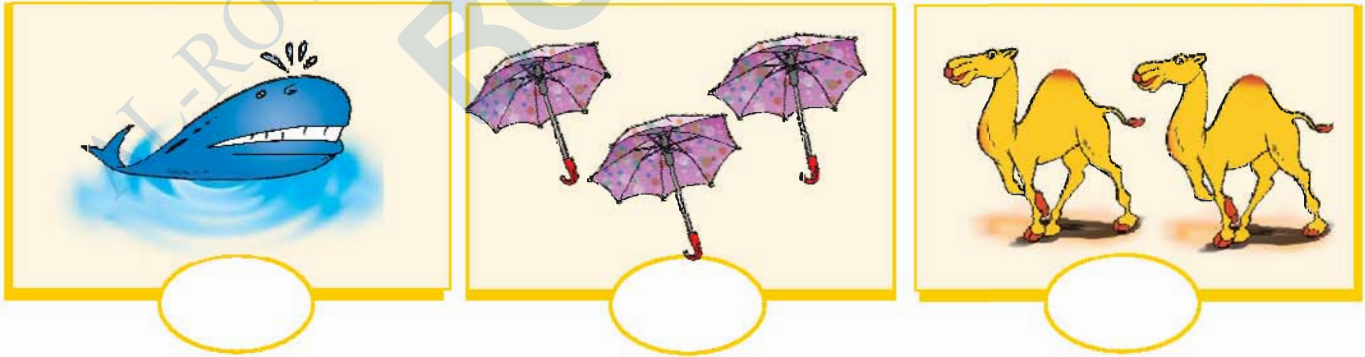

AL-ROWAD FOR PUBLISHING & DISTRIBUTION
BOOK MAKERS

أكتب العدد 3 :

3	3	3	3	3	3	3
3	3	3	3	3	3	3
3						
3						
3						
3						

ضع ◯ حول العدد المناسب:

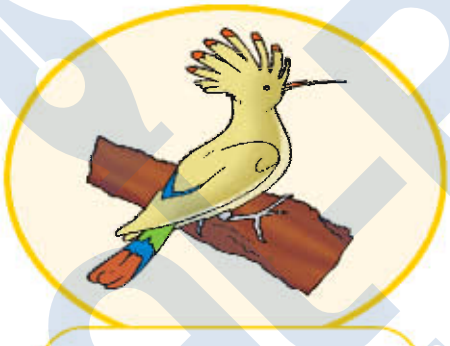

3 2 1

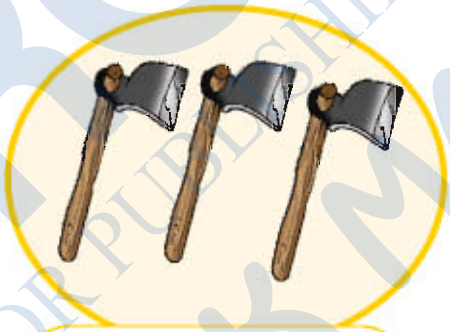

3 2 1

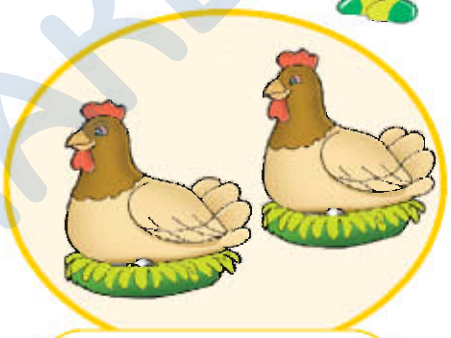

3 2 1

أكتب العدد المناسب :

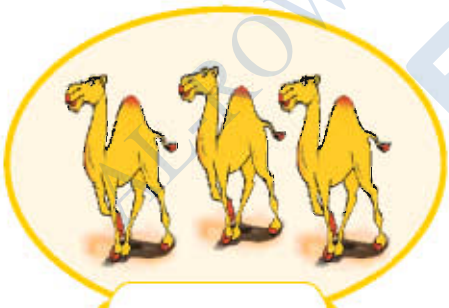

.....

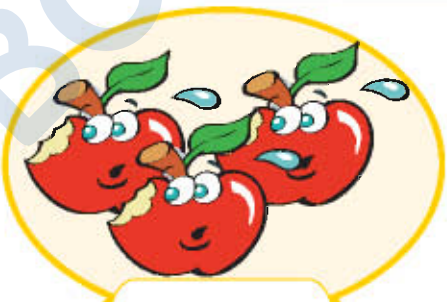

.....

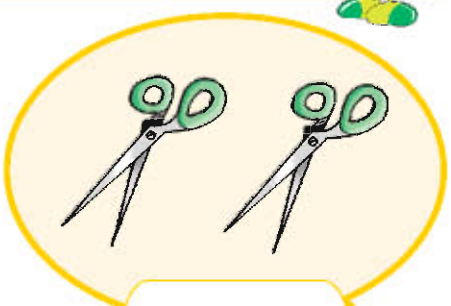

.....

ALROWAD FOR PUBLISHING & DISTRIBUTION BOOK MAKERS

تعلم :

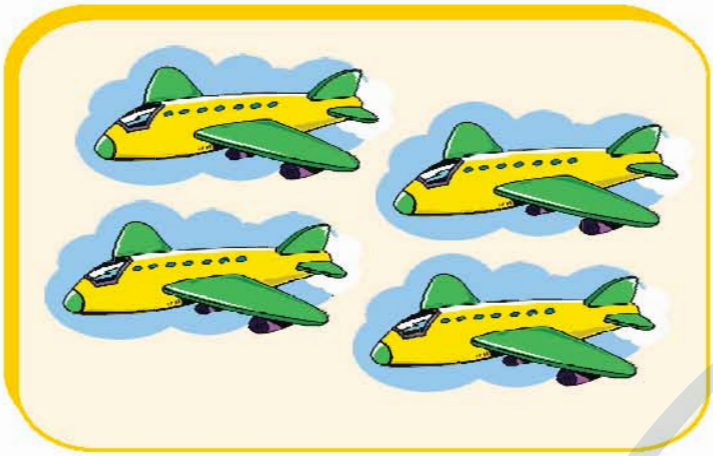

4

لوّن:

4 4 4 4

ضع ◯ حول الصورة التي تحتوي على 4 عناصر :

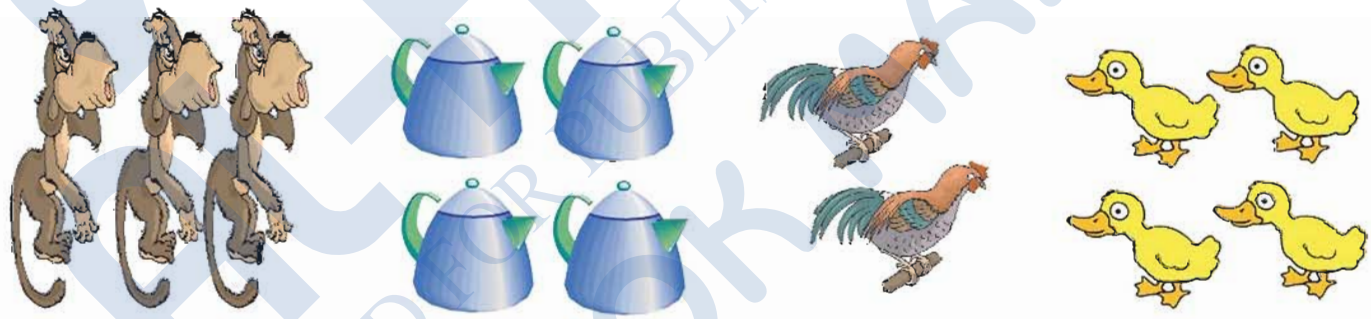

لون ◯ أسفل الصورة التي تحتوي على 4 عناصر :

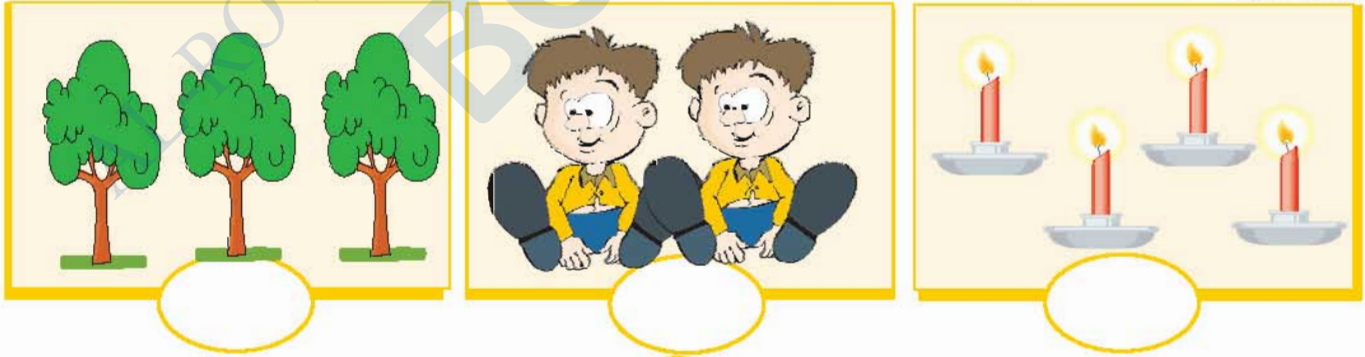

AL-BOUAD BOOK MAKERS
BOUAD FOR PUBLISHING & DISTRIBUTION

أكتب العدد 4 :

4	4	4	4	4	4	4
4	4	4	4	4	4	4
						4
						4
						4
						4

ضع ◯ حول العدد المناسب:

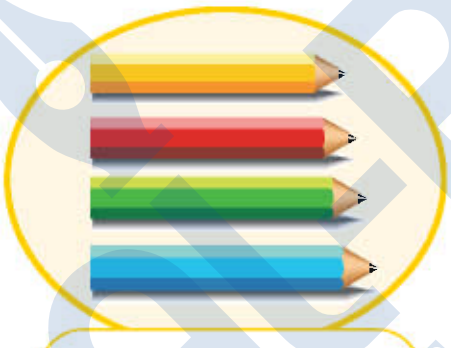

4 3 2

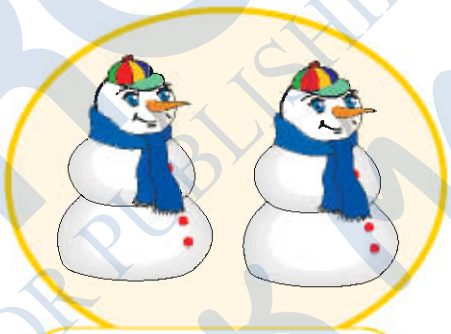

4 3 2

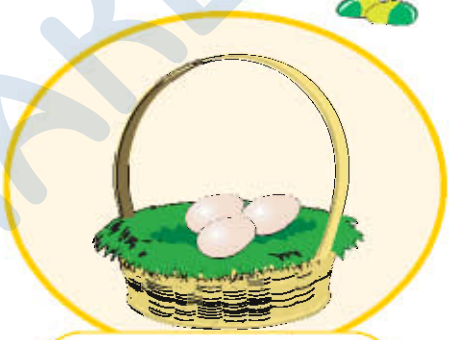

4 3 2

أكتب العدد المناسب :

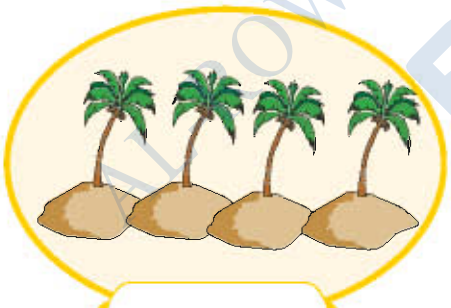

.....

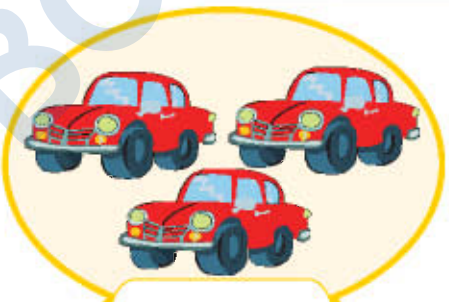

.....

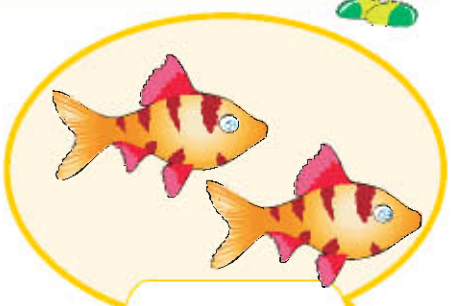

.....

ALROWAD FOR PUBLISHING & DISTRIBUTION
ALROWAD BOOKMAKERS

تعلم :

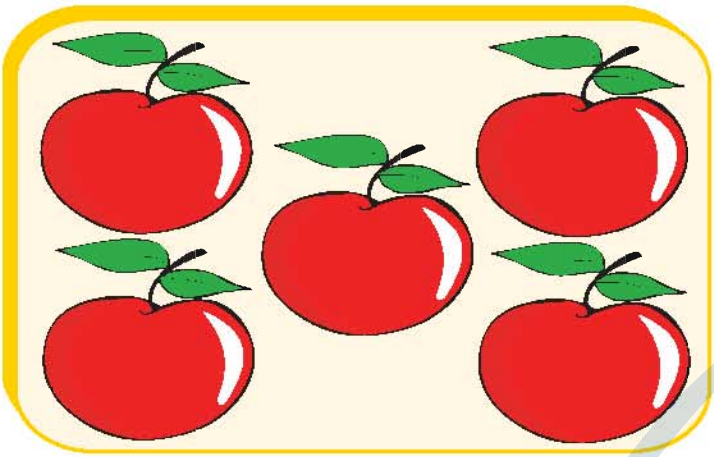

5

لوّن:

5 5 5 5

ضع ◯ حول الصورة التي تحتوي على 5 عناصر :

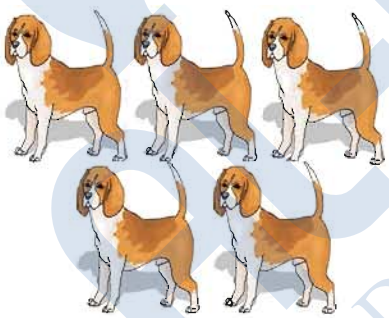

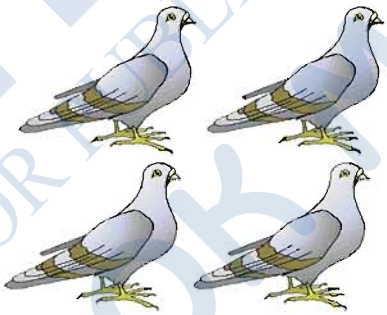

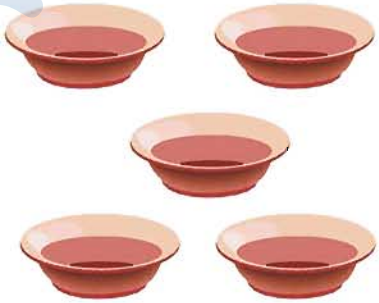

لون ◯ أسفل الصورة التي تحتوي على 5 عناصر :

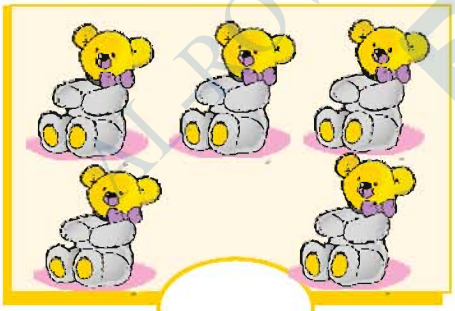

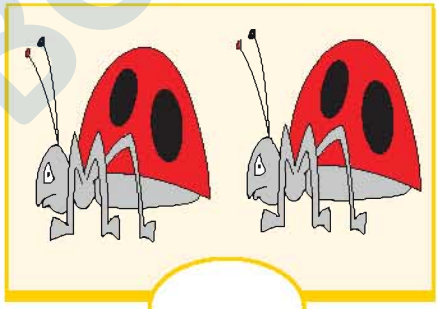

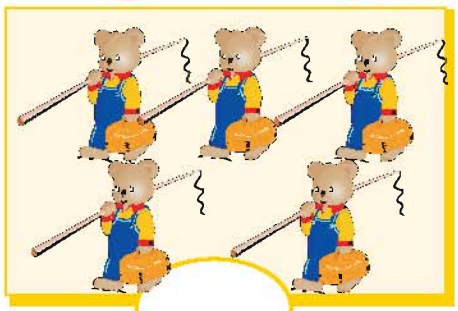

AL ROWAD BOOK MAKERS
AL ROWAD FOR PUBLISHING & DISTRIBUTION